2D and 3D Shapes

WORKSHEET#8

Join the clues with the right shape.

1)

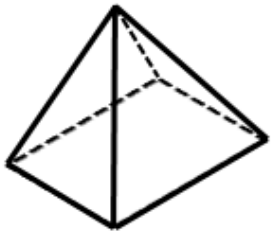

It's a shape with:

6 square faces and **8** vertices

2)

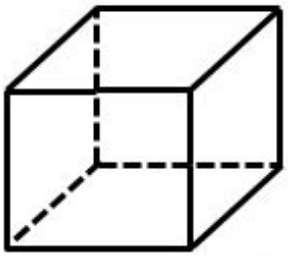

It's a shape with:

4 rectangle faces and **12** edges

3)

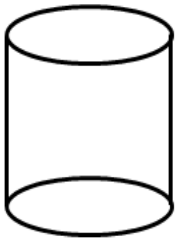

It's a shape with:

4 triangular faces and **5** vertices

4)

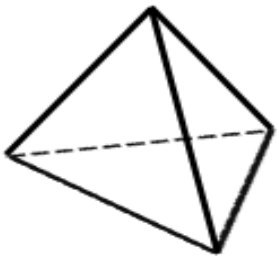

It's a shape with:

2 triangular faces and **9** edges

5)

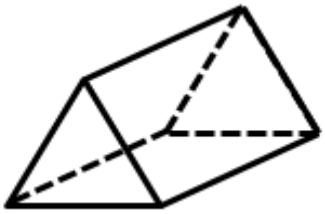

It's a shape with:

4 triangular faces and **4** vertices

6)

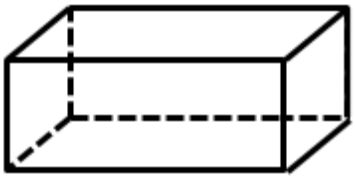

It's a shape with:

2 circular faces and 1 curved face

"Please log in to www.letsshareknowledge.com for more worksheets"

ANSWERS

1) cube

2) cuboid

3) square based pyramid

4) triangular prism

5) tetrahydron

6) cylinder

"Please log in to www.letsshareknowledge.com for more worksheets"