Ordering sets from least to greatest and greatest to least

WORKSHEET#2

Determine the number of objects in each box and arrange the following numbers from least to greatest.

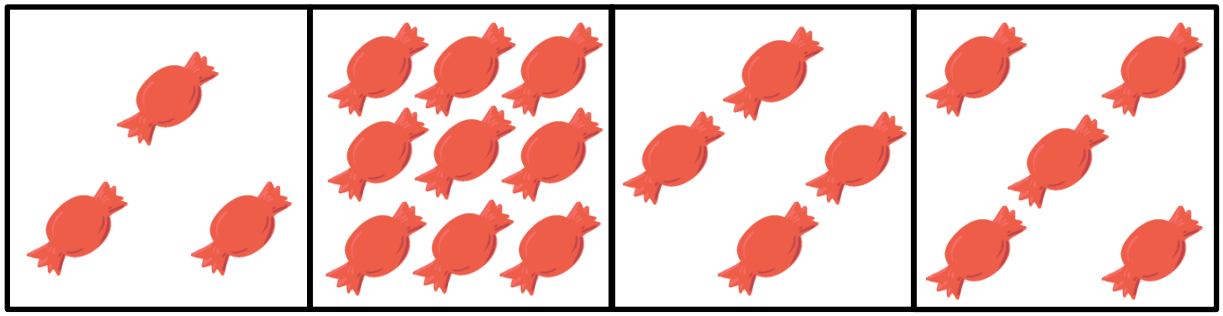

____ ____ ____ ____

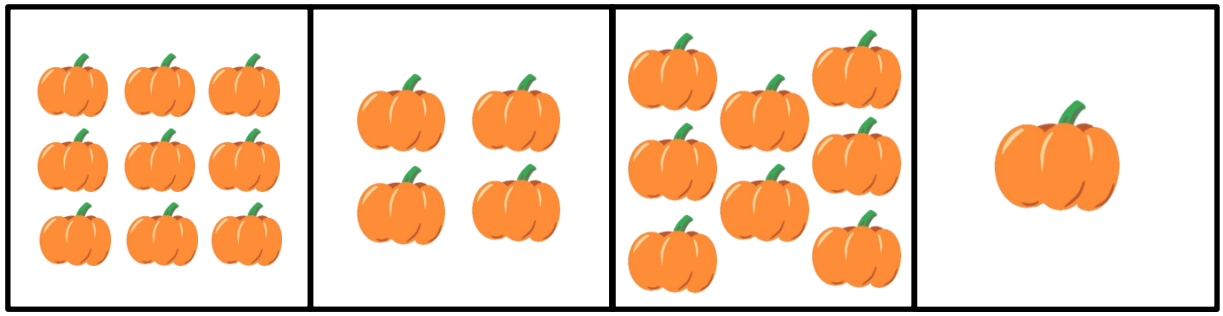

____ ____ ____ ____

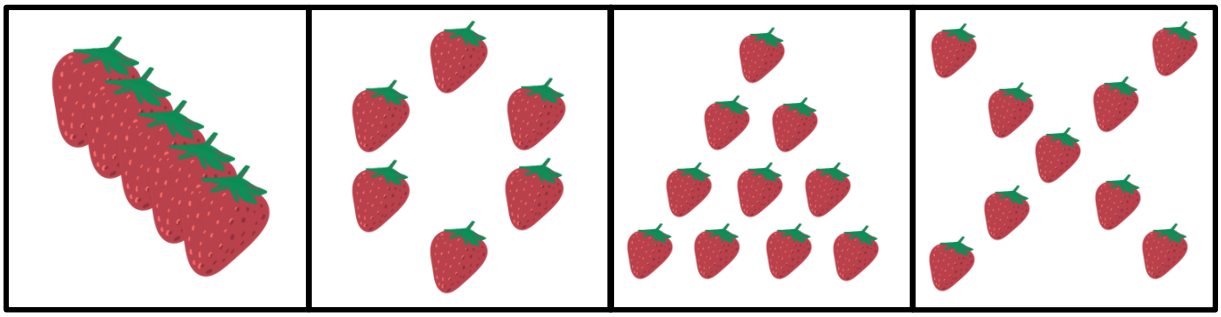

____ ____ ____ ____

"Please log in to www.letsshareknowledge.com for more worksheets"

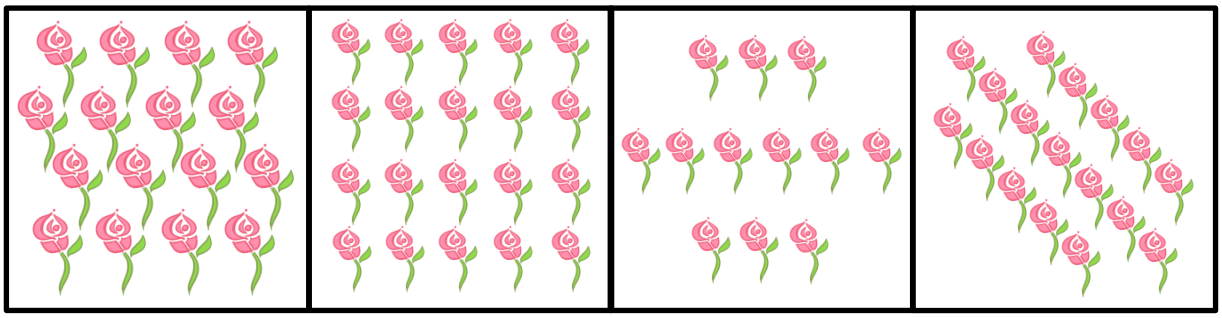

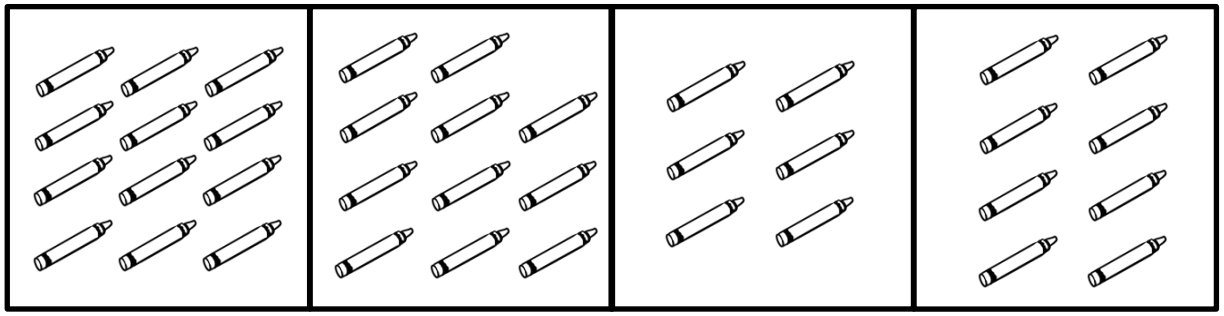

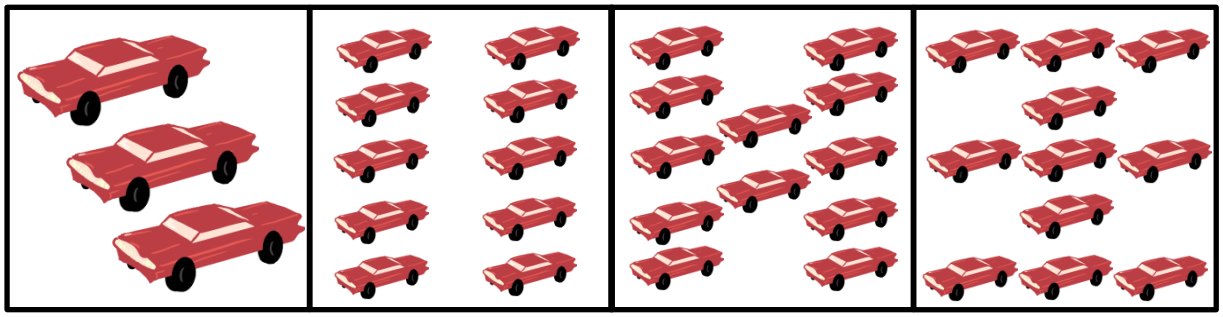

"Please log in to www.letsshareknowledge.com for more worksheets"

ANSWERS

CANDIES	-	3, 9, 4, 5	-	3, 4, 5, 9
PUMPKINS	-	9, 4, 8, 1	-	1, 4, 8, 9
STRAWBERRIES	-	5, 6, 10, 9	-	5, 6, 9, 10
FLOWERS	-	16, 20, 12, 17	-	12, 17, 16, 20
CRAYONS	-	12, 11, 6, 8	-	6, 8, 11, 12
CARS	-	3, 10, 12, 11	-	3, 10, 11, 12

"Please log in to www.letsshareknowledge.com for more worksheets"