Nets
WORKSHEET#1

1. Complete the table.

	Cube 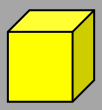	Cuboid 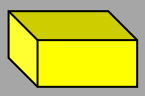	Rectangular prism 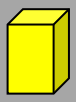	Square-based pyramid 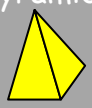	Triangular prism 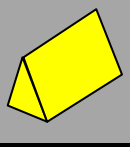
Face shape	**6 squares**				
Net	**A**				

A

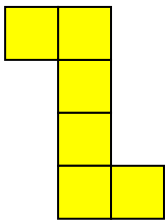

B

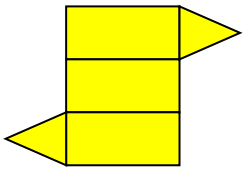

C

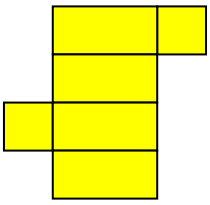

D

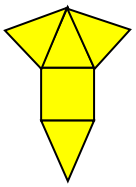

E

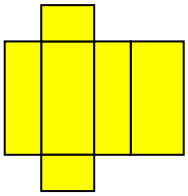

2.

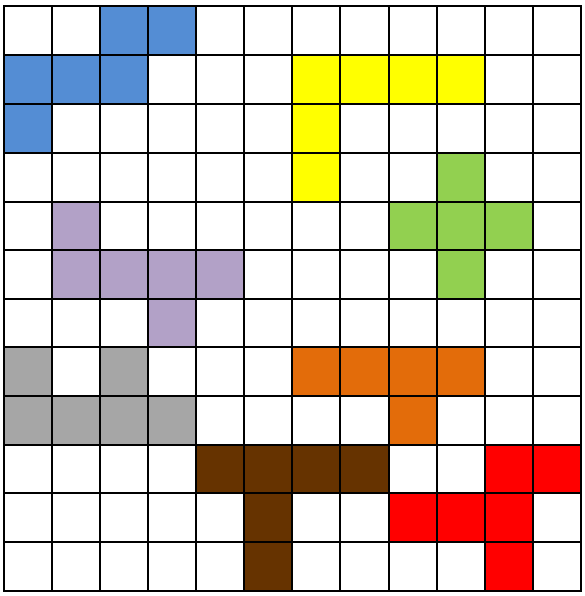

Choose the color that represents a cube net.

a) Red
b) Green
c) Orange
d) Grey
e) Purple
f) Yellow
g) Brown
h) Blue

"Please log in to www.letsshareknowledge.com for more worksheets"

ANSWERS

1.

	Cube 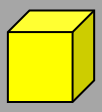	Cuboid 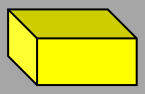	Rectangular prism 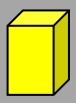	Square-based pyramid 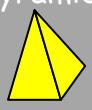	Triangular prism 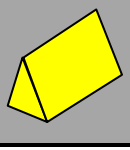
Face shape	**6 squares**	**6 rectangles**	**2 squares and 4 rectangles**	**1 square and 4 triangles**	**2 triangles and 3 rectangles**
Net	**A**	**E**	**C**	**D**	**B**

2. **a, e and h**