12-hour & 24-hour Clock

WORKSHEET#3

Draw the following 24-hour clock times on the clocks. Also write the time in 12-hour clock below.

1)

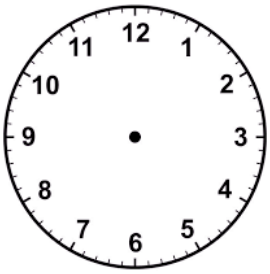

15:00

_____

2)

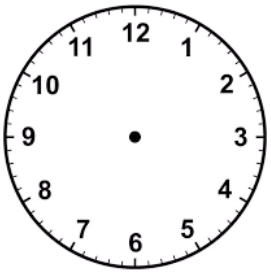

00:30

_____

3)

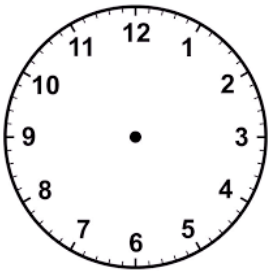

19:45

_____

4)

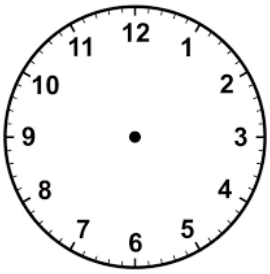

02:10

_____

5)

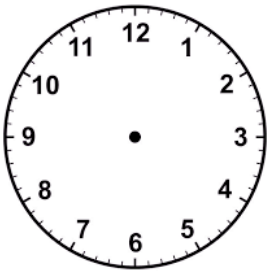

21:05

_____

6)

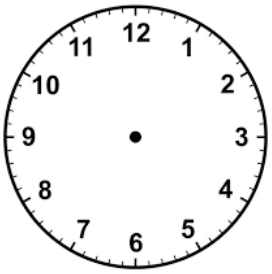

13:25

_____

7)

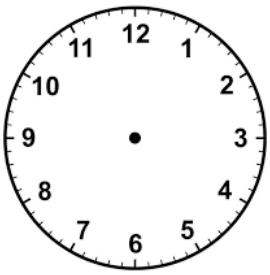

17:55

_____

8)

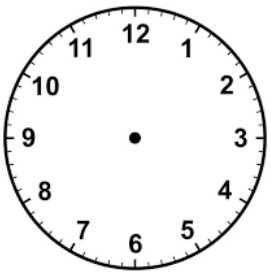

23:05

_____

9)

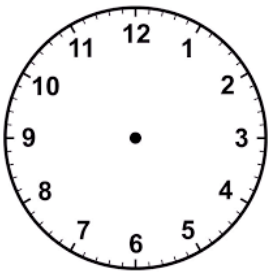

05:40

_____

"Please log in to www.letsshareknowledge.com for more worksheets"

ANSWERS

1)

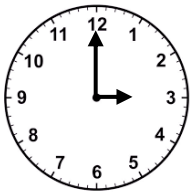

3:00 p.m.

2)

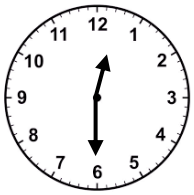

12:30 a.m.

3)

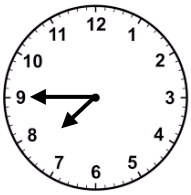

7:45 p.m.

4)

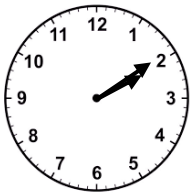

2:10 a.m.

5)

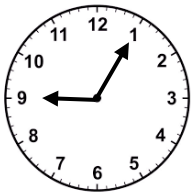

9:05 p.m.

6)

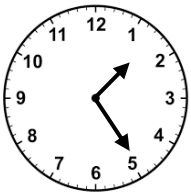

1:25 p.m.

7)

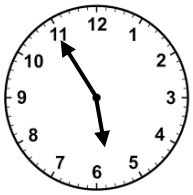

5:55 p.m.

8)

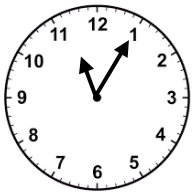

11:05 p.m.

9)

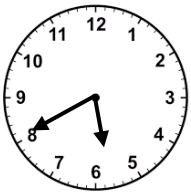

05:40 a.m.

"Please log in to www.letsshareknowledge.com for more worksheets"