Carroll & Venn Diagrams

WORKSHEET#4

Answer the questions based on the following Carroll Diagram.

	4 years old	5 years old
Goes to school	Anna	Flinn, Bill, Bon
Doesn't go to school	Sam, James	Sana, Sara

1) Name the children who are 4 years old but but doesn't go to school?

2) Name the children who are 5 years old and go to school?

3) Is Sam 4 years old and also goes to school?

4) Name all the children who go to school?

5) Name all the children who are 5 years old?

"Please log in to www.letsshareknowledge.com for more worksheets"

ANSWERS

1) Sam and James

2) Flinn, Bill and Bon

3) No, he doesn't go to school

4) Anna, Flinn, Bill and Bon

5) Flinn, Bill, Bon, Sara and Sana

"Please log in to www.letsshareknowledge.com for more worksheets"