Finding Perimeters

WORKSHEET#10

Find the **perimeter** of following shapes.
(The measurements are not according to the scale.)

1.

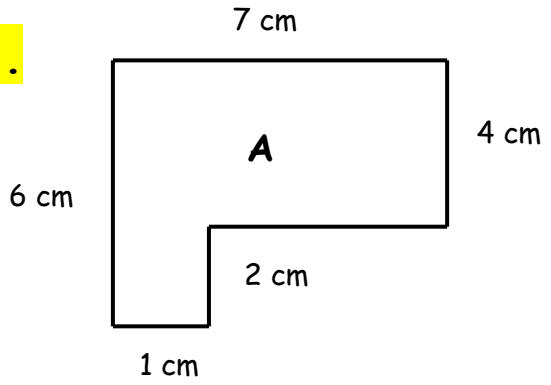

Perimeter: _____ cm

2.

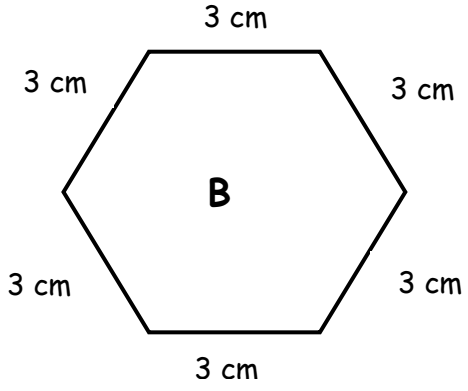

Perimeter: _____ cm

3.

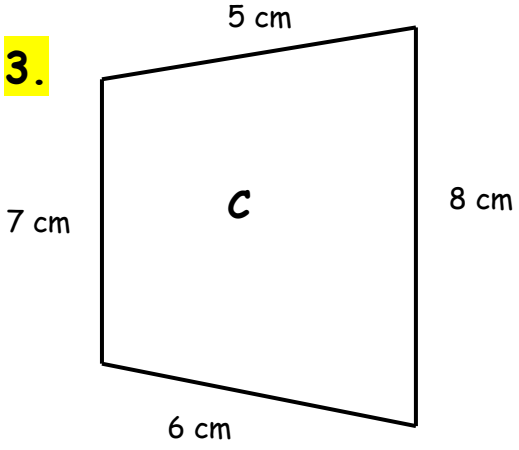

Perimeter: _____ cm

4.

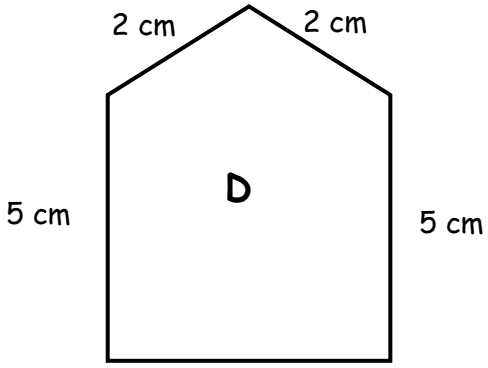

Perimeter: _____ cm

5. Which shape has the greatest perimeter?

"Please log in to www.letsshareknowledge.com for more worksheets"

ANSWERS

1. 20 cm
2. 18 cm
3. 26 cm
4. 14 cm

Shape 'C' has the greatest perimeter.

"Please log in to www.letsshareknowledge.com for more worksheets"