Congruent Shapes

WORKSHEET#4

Write **congruent** or **not congruent** for each pair of shapes.

1) 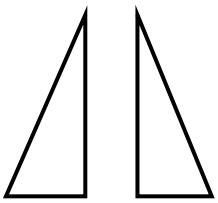

2) 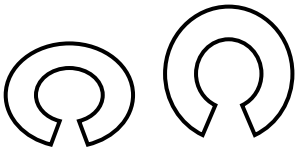

3) 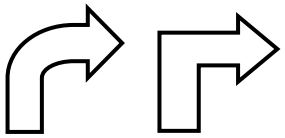

4) 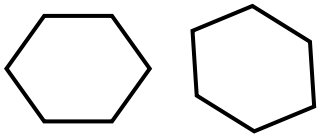

5) 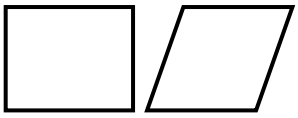

6) 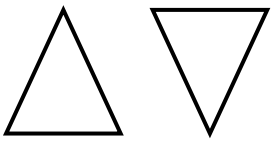

7) 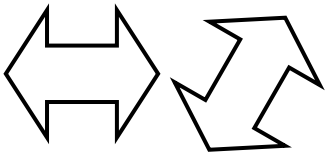

8) 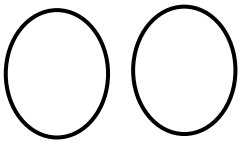

9) 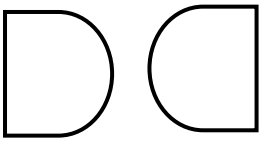

10) 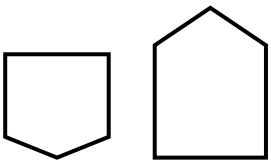

11) 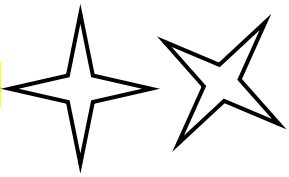

12) 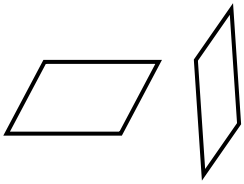

"Please log in to www.letsshareknowledge.com for more worksheets"

ANSWERS

1) congruent
2) not congruent
3) not congruent
4) congruent
5) not congruent
6) congruent
7) congruent
8) congruent
9) congruent
10) not congruent
11) congruent
12) not congruent

"Please log in to www.letsshareknowledge.com for more worksheets"