Measurement Facts

WORKSHEET#8

Answer the following questions.

1. How many inches are there in a foot? →

2. How many inches are there in a yard? →

3. How many centimeters are there in a meter? →

4. How many centimeters are there in a decimeter? →

5. How many millimeters are there in a meter? →

6. How many decimeters are there in a meter? →

"Please log in to www.letsshareknowledge.com for more worksheets"

ANSWERS

1) 12

2) 36

3) 100

4) 10

5) 1000

6) 10

"Please log in to www.letsshareknowledge.com for more worksheets"