Counting and Making Bills

WORKSHEET#8

Count the bills and match with the item you can buy with it.

1.

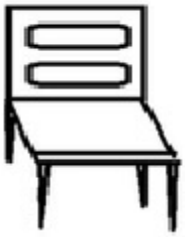

$50 $20 $20 $1 $1

$70

2.

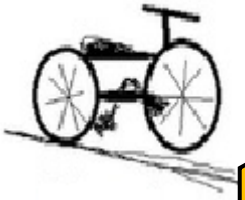

$20 $10 $10 $10

$92

3.

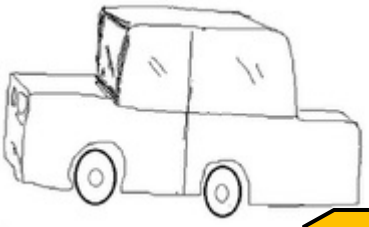

$10 $10 $5 $5 $5

$50

4.

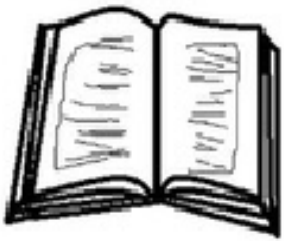

$20 $20

$10 $10 $10

$35

ANSWERS

1) Bicycle for $92

2) Car for $50

3) Book for $35

4) Chair for $70

"Please log in to www.letsshareknowledge.com for more worksheets"