Counting and Making Bills

WORKSHEET#5

The shopkeeper has displayed a price list of the items at his shop on a wall. Count the money below & write what you can buy with it.

PRICE LIST

1. **Book - $ 25**

2. **Shoes - $ 28**

3. **Pencils - $ 8**

4. **Football - $ 14**

1.

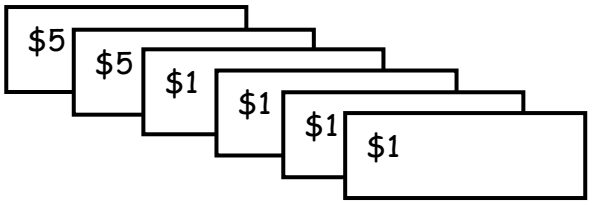

2.

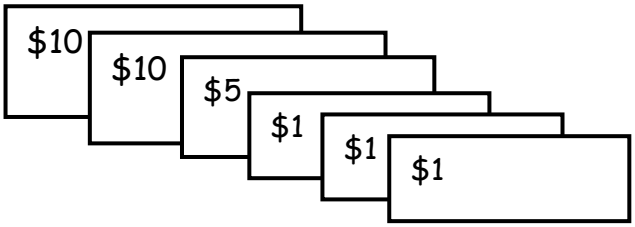

3.

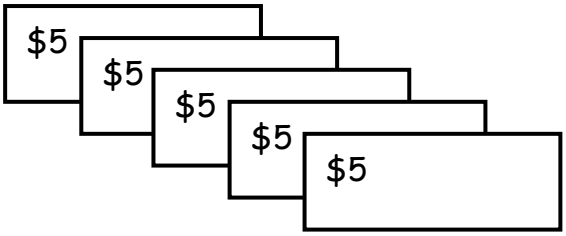

4.

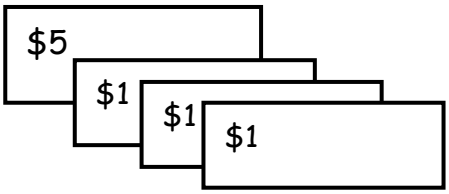

"Please log in to www.letsshareknowledge.com for more worksheets"

ANSWERS

1. Football
2. Shoes
3. Book
4. Pencils

"Please log in to www.letsshareknowledge.com for more worksheets"