The value of 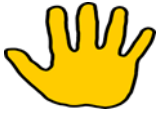 . From ones to ten thousands

Worksheet No.8: Solve the following problem using the empty number line.

1.

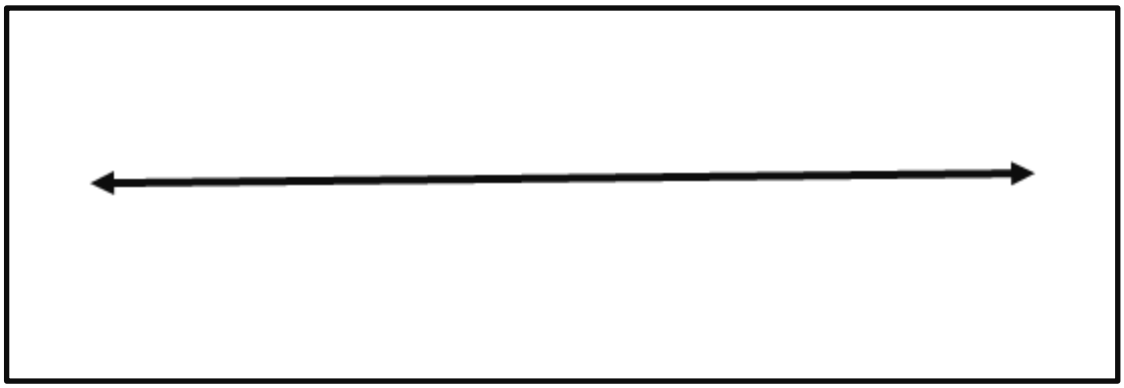

Its Christmas time. Your three aunt gave you $50, $20 and $30 and two uncle gives $45 each. You have your savings for one whole year amounting to $1350.How much money do you have in total?

2.

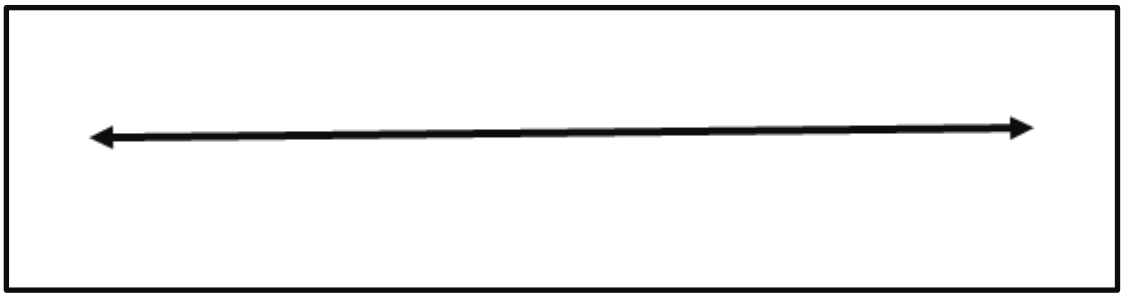

John has 11 $1000 bill. How much money does he have?

3.

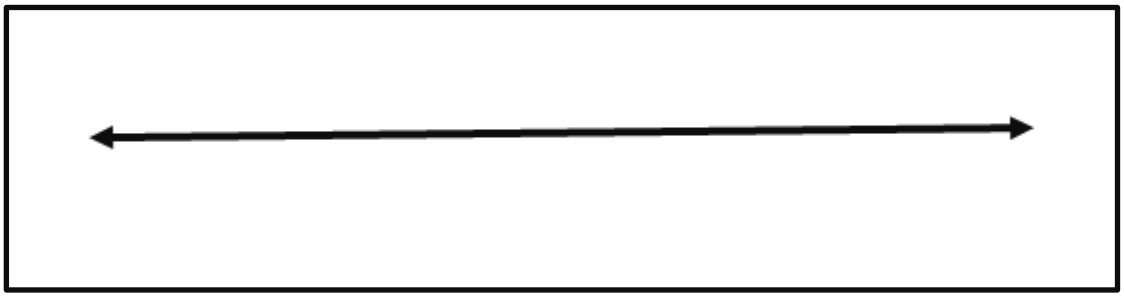

Ms. Anna has $13,400 cash on hand .She wants to divide it equally to her five nephews. How much each nephew gets?

The value of 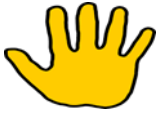 . From ones to ten thousands

Answer Key:

Worksheet No.8

Observe proper units

1. $1540 2. $11000 3. $2680

1.