WORKSHEET#5

**Place the following fractions on the number lines below.**

1.

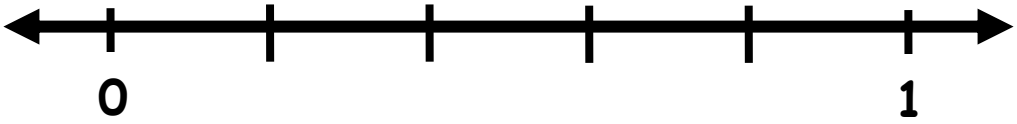

$\frac{2}{5}$

2.

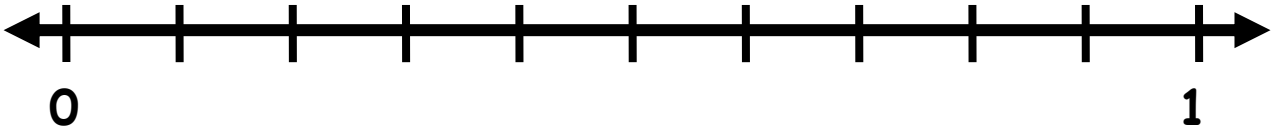

$\frac{2}{10}$

3.

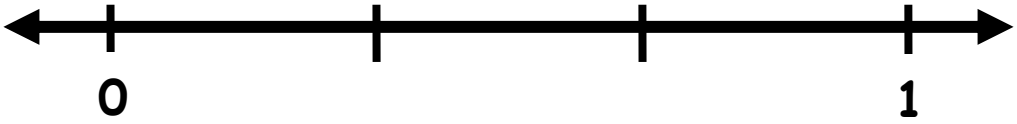

$\frac{2}{3}$

4.

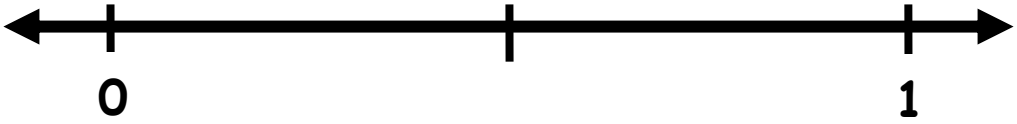

$\frac{1}{2}$

"Please log in to www.letsshareknowledge.com for more worksheets"

**ANSWERS**

## WORKSHEET#5

1) 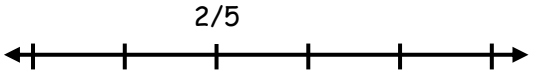


3) 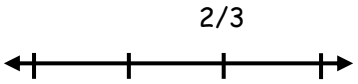


2) 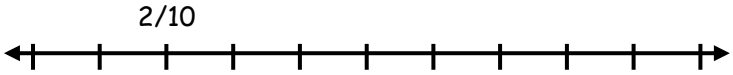


4) 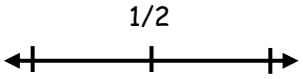


"Please log in to www.letsshareknowledge.com for more worksheets"