WORKSHEET#4

Place the following fractions on the number lines below.

1.

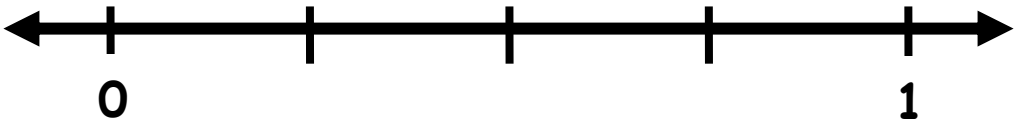

$\frac{3}{4}$

2.

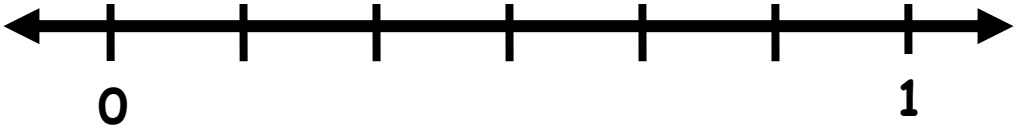

$\frac{4}{6}$

3.

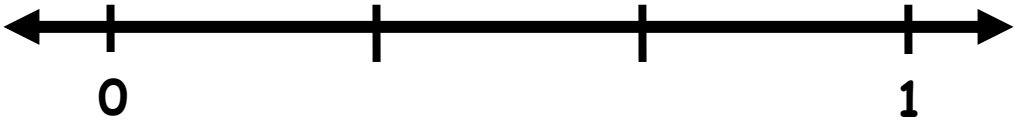

$\frac{1}{3}$

4.

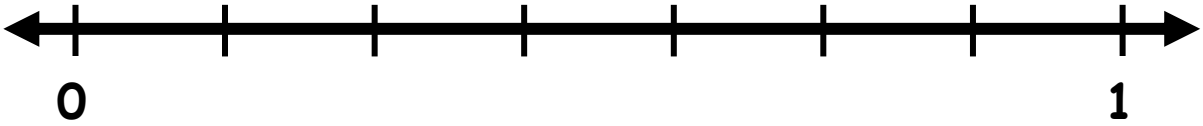

$\frac{3}{7}$

"Please log in to www.letsshareknowledge.com for more worksheets"

ANSWERS

WORKSHEET#4

1) 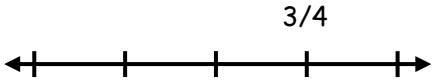

2) 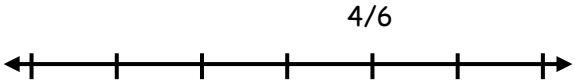

3) 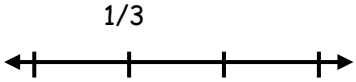

4) 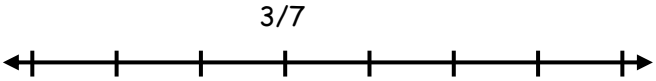

"Please log in to www.letsshareknowledge.com for more worksheets"