WORKSHEET#9

Plot the fractions on the number lines below.

1.

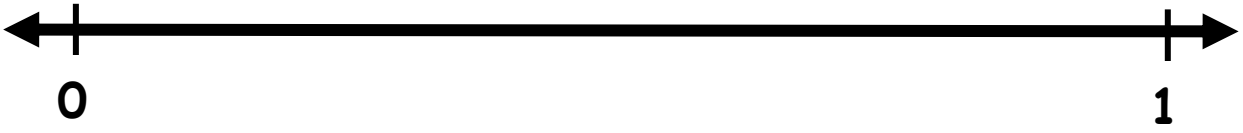

$\frac{1}{7}$

2.

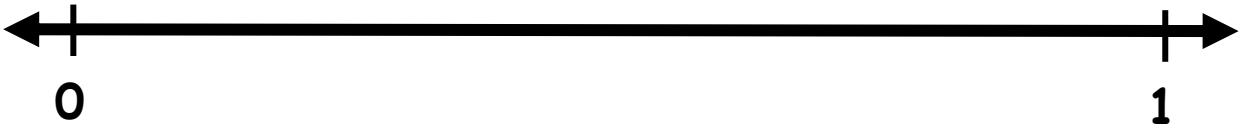

$\frac{1}{4}$

3.

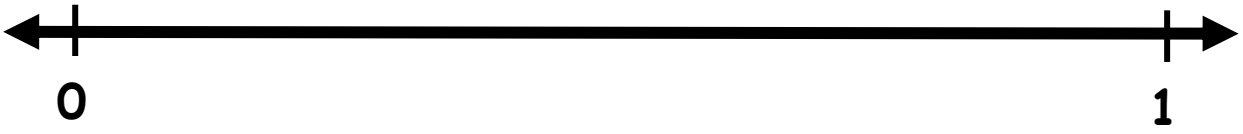

$\frac{2}{6}$

4.

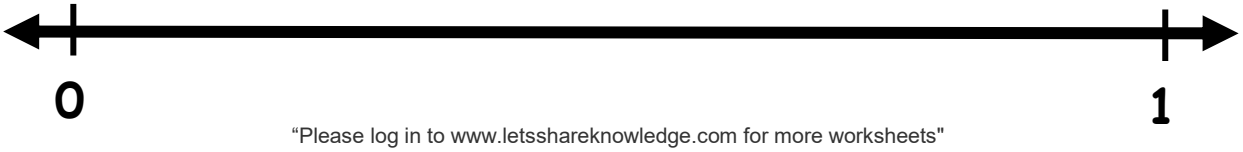

$\frac{4}{5}$

"Please log in to www.letsshareknowledge.com for more worksheets"

ANSWERS

WORKSHEET#9

1)

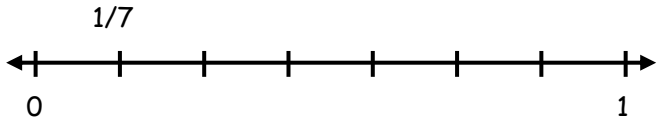

2)

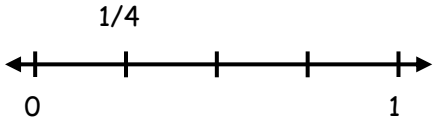

3)

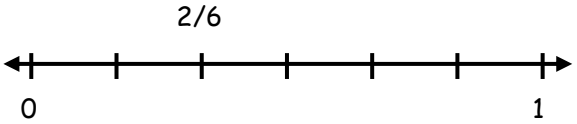

4)

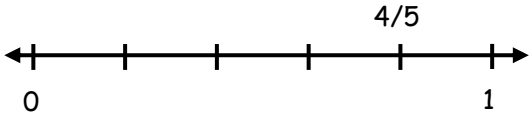

"Please log in to www.letsshareknowledge.com for more worksheets"