WORKSHEET#4

Solve the following fractions word problems.

1) There are 15 slices of pizza. Sally ate $\frac{1}{3}$ of it. How many slices did sally eat?

2) Mommy baked 6 cakes yesterday. She gave 5 cakes to her friends. What fraction of cakes she kept for herself?

3) Sara bought a book which has 30 chapters. She has read $\frac{8}{30}$ of the book. What fraction of book she still has to read?

4) Mom gave me 20 candies. I ate $\frac{1}{2}$ candies with my sister. How many candies did we eat?

5) Mom had $\frac{2}{3}$ cup of flour for baking. She used $\frac{1}{3}$ cup for making cookies. What fraction of flour is left with her?

6) Mom cleaned $\frac{3}{5}$ of the house in the morning and only $\frac{1}{5}$ in the evening as she was tired? How much of the house she cleaned al together?

"Please log in to www.letsshareknowledge.com for more worksheets"

ANSWERS

WORKSHEET#4

1) 5 2) 1/6 3) 22/30 4) 10 5) 1/3 6) 4/5

"Please log in to www.letsshareknowledge.com for more worksheets"