WORKSHEET#5

What fractions of the circles are shaded?

1. 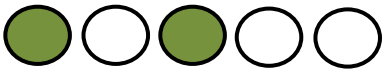

_____

2. 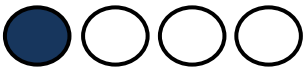

_____

3. 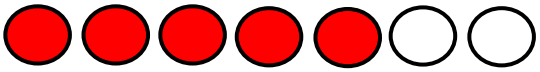

_____

4. 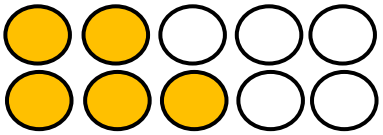

_____

5. 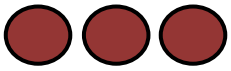

_____

6. 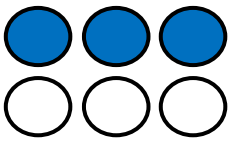

_____

7. 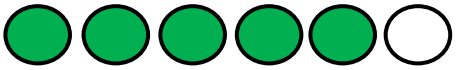

_____

8. 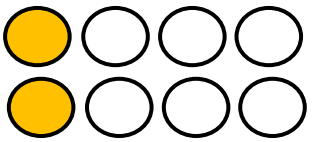

_____

9. 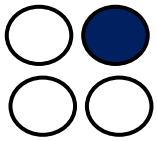

_____

10. 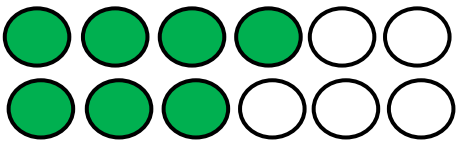

_____

"Please log in to www.letsshareknowledge.com for more worksheets"

ANSWERS

WORKSHEET#5

1) 2/5 2) 1/4 3) 5/7 4) 5/10 5) 3/3 6) 3/6

7) 5/6 8) 2/8 9) 1/4 10) 7/12

"Please log in to www.letsshareknowledge.com for more worksheets"