WORKSHEET#1

Write the equivalent fractions for the following figures.

1

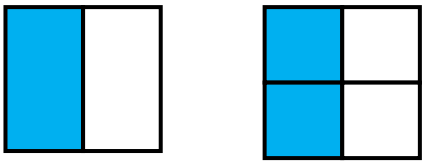

_____ = _____

2

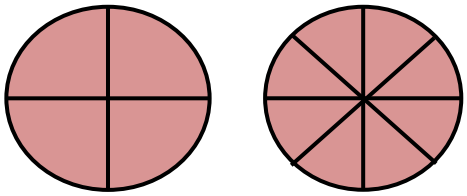

_____ = _____

3

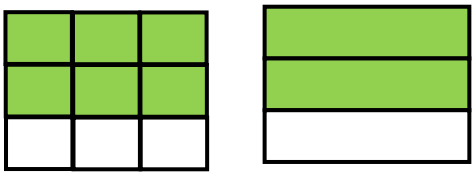

_____ = _____

4

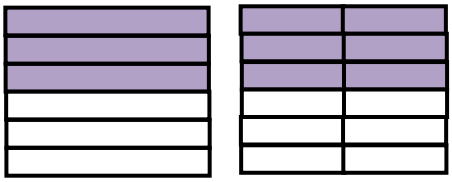

_____ = _____

5

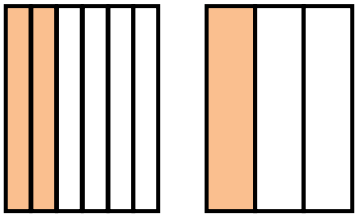

_____ = _____

6

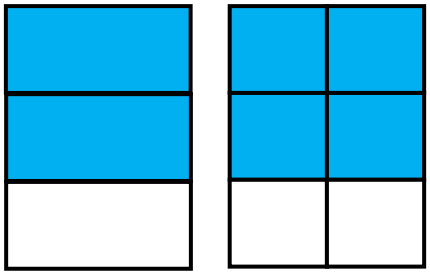

_____ = _____

"Please log in to www.letsshareknowledge.com for more worksheets"

ANSWERS

WORKSHEET#1

1) 1/2 = 2/4

2) 4/4 = 8/8

3) 6/9 = 2/3

4) 3/6 = 6/12

5) 2/6 = 1/3

6) 2/34/6

"Please log in to www.letsshareknowledge.com for more worksheets"