WORKSHEET#9

The number lines below shows the numbers with the interval of 10,000. Solve the sums with the help of number lines. Make 'arrows' on the number lines to show your working.

1.

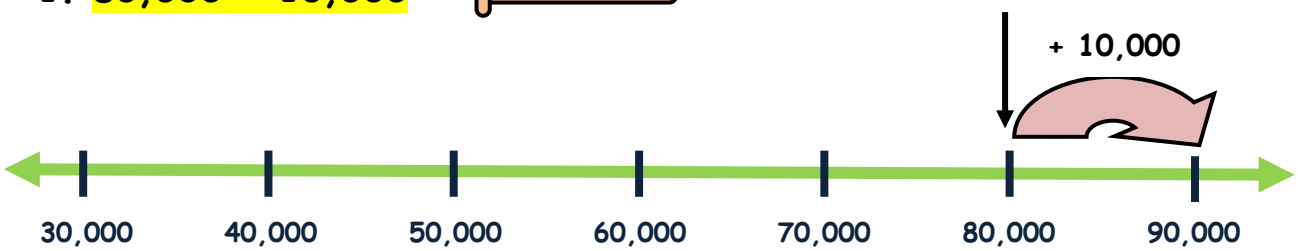

80,000 + 10,000 =

2.

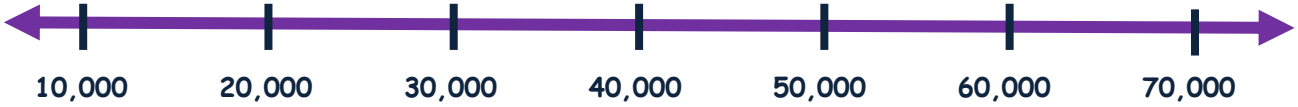

40,000 – 20,000 =

3.

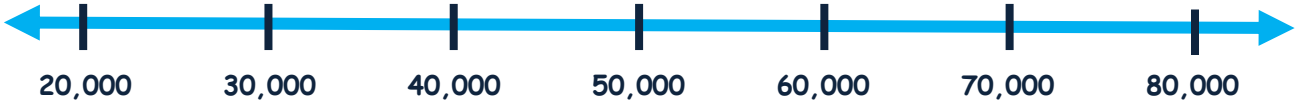

30,000 + 30,000 =

4.

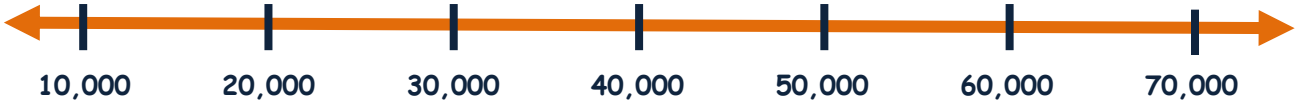

60,000 – 40,000 =

"Please log in to www.letsshareknowledge.com for more worksheets"

ANSWERS

WORKSHEET#9

1) 90,000 2) 20,000 3) 60,000 4) 20,000

"Please log in to www.letsshareknowledge.com for more worksheets"