WORKSHEET#10

Find the answer & write the division equation for the following problems.

1.

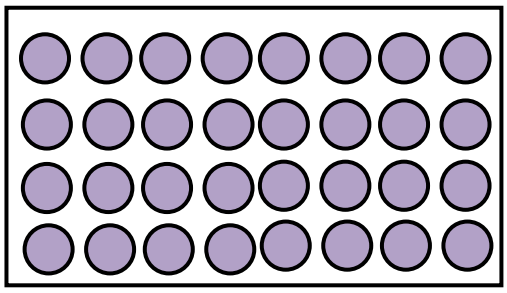

Make groups of 4

There are _____ groups of 4 balls.

32 ÷ 4 = ☐

2.

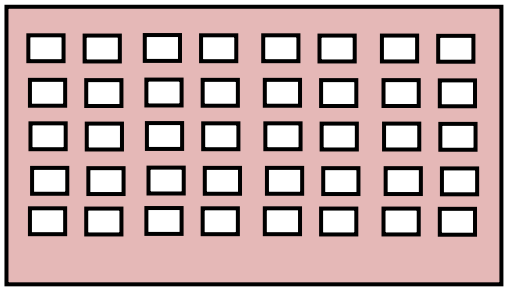

Make groups of 10

There are _____ groups of 10 squares.

40 ÷ 10 = ☐

3.

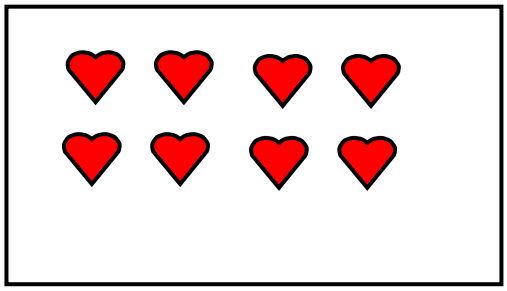

Divide equally in 2 groups

There are _____ hearts in each group.

8 ÷ 2 = ☐

4.

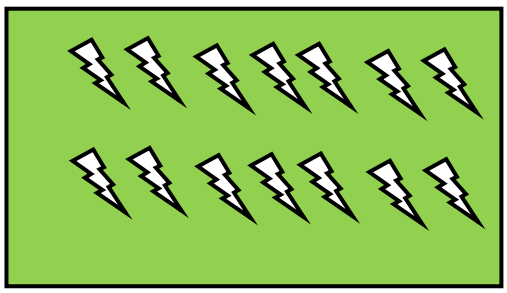

Divide equally in 7 groups

There are _____ items in each group.

14 ÷ 7 = ☐

"Please log in to www.letsshareknowledge.com for more worksheets"

ANSWERS

WORKSHEET#10

1) 8 2) 4 3) 4 4) 2

(same number in both the blanks)

"Please log in to www.letsshareknowledge.com for more worksheets"