WORKSHEET # 2

Draw the correct number of beads on each abacus to show the numbers.

1)

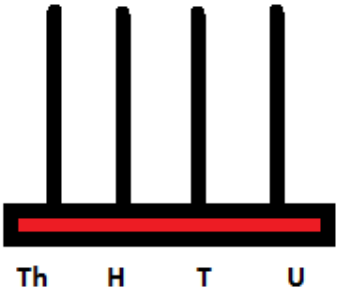

2304

2)

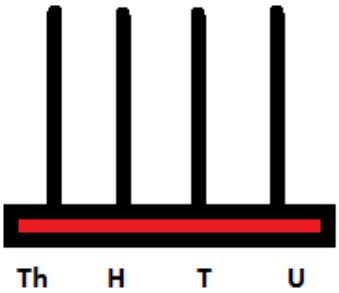

1425

3)

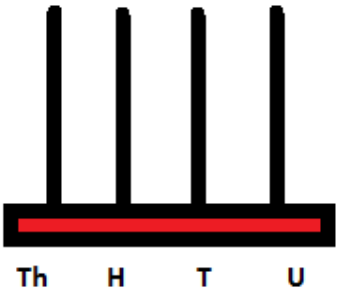

3001

4)

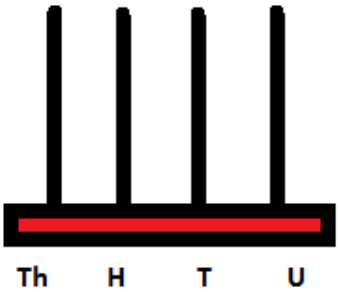

3333

5)

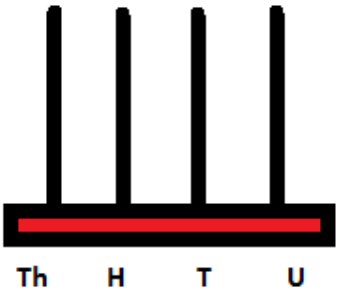

6145

6)

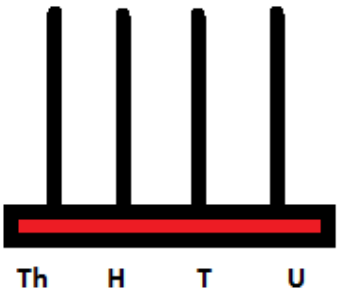

4351

"Please log in to www.letsshareknowledge.com for more worksheets"

ANSWERS

Worksheet # 2

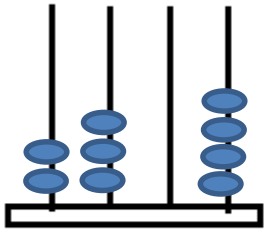

1)

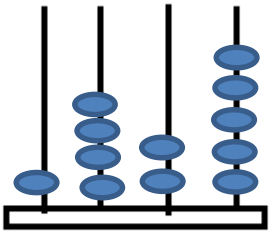

2)

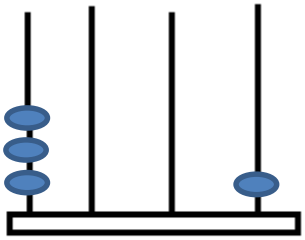

3)

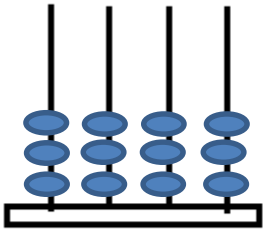

4)

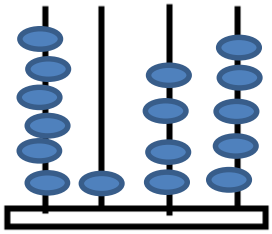

5)

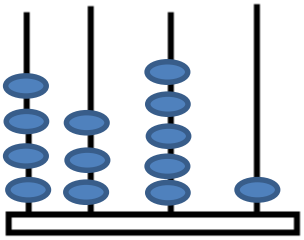

6)