Name: _____

Squares and Rectangles

Draw lines to make

4 squares

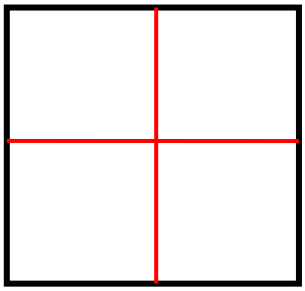

2 rectangles

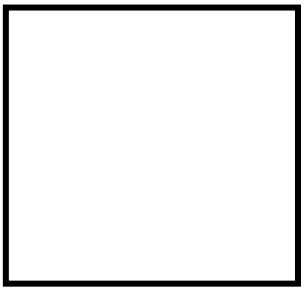

How many squares will fit the rectangle?

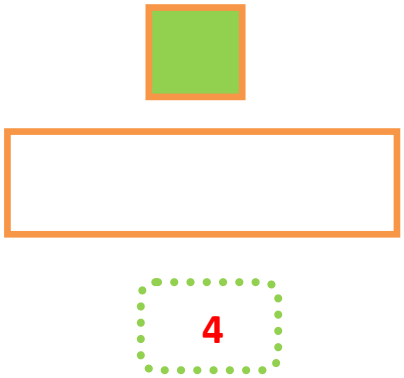

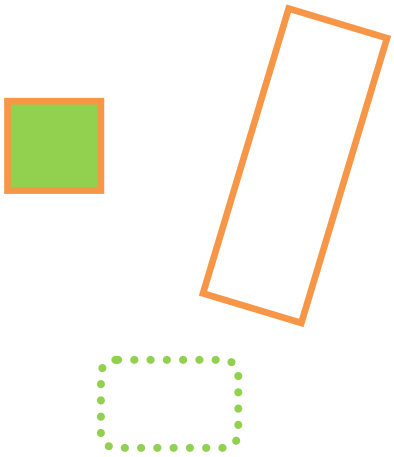

Make a rectangle using these squares and rectangles.

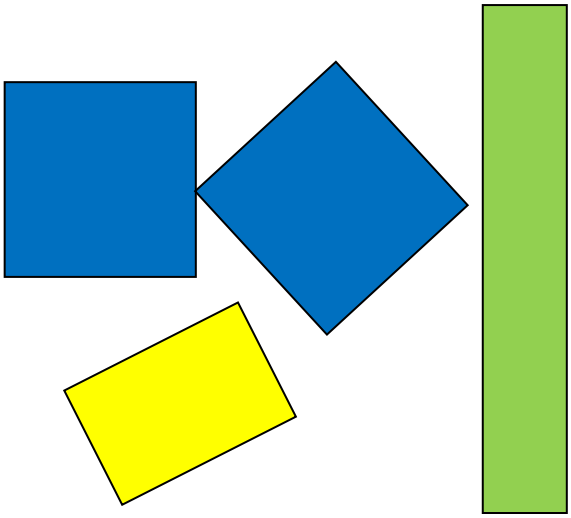

ANSWER

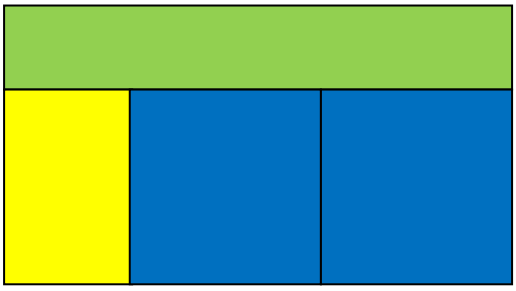

"Visit www.letsshareknowledge.com for more worksheets"

Name: _____

Squares and Rectangles

Draw lines to make

3 rectangles

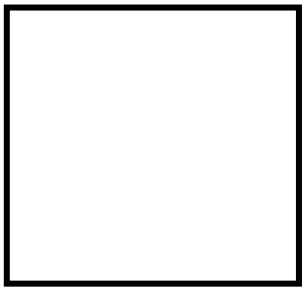

4 rectangles

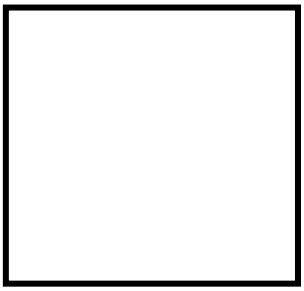

How many squares will fit the rectangle?

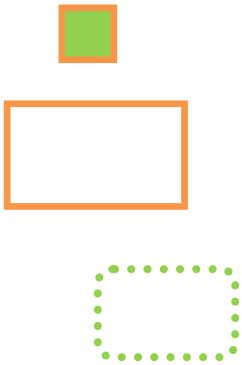

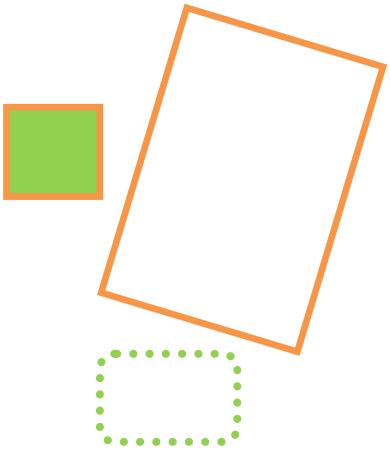

Make a rectangle using these squares and rectangles.

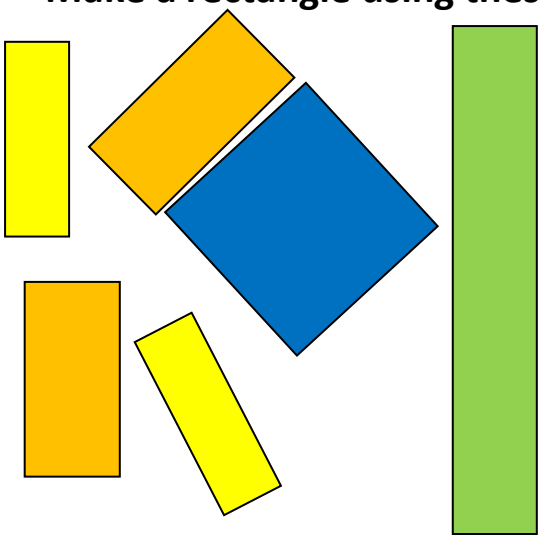

ANSWER

Name: _____

Squares and Rectangles

Draw lines to make

4 rectangles

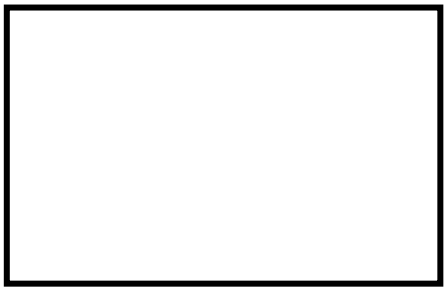

2 squares

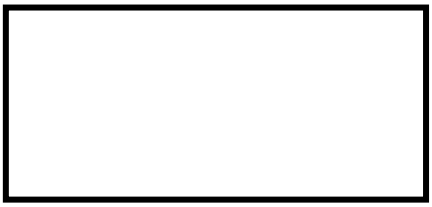

How many squares will fit the rectangle?

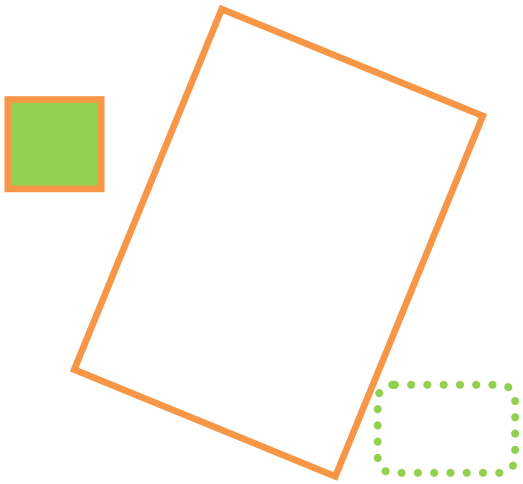

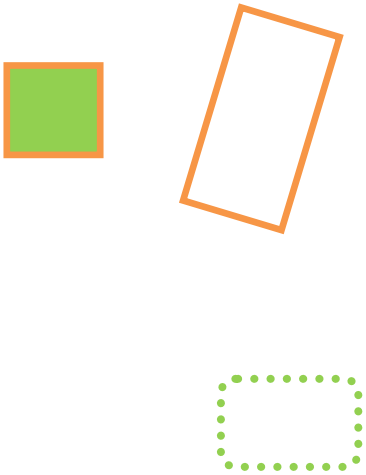

Make a rectangle using these squares and rectangles.

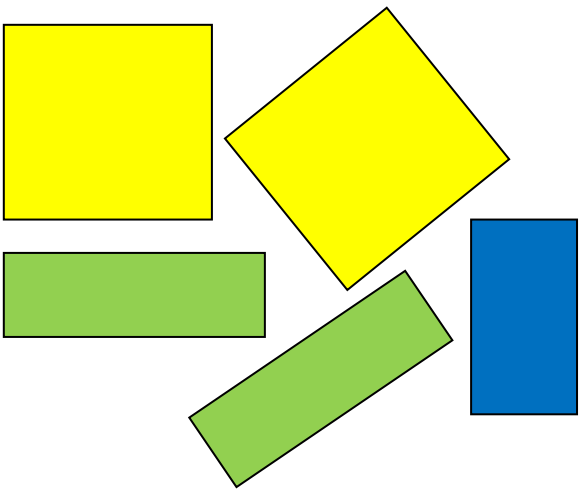

ANSWER

Name: _____

Squares and Rectangles

Draw lines to make

2 squares 1 rectangle

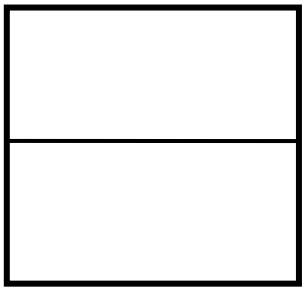

2 rectangles 1 square

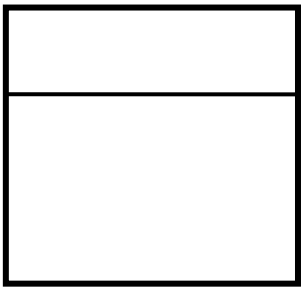

How many green squares will fit the orange square?

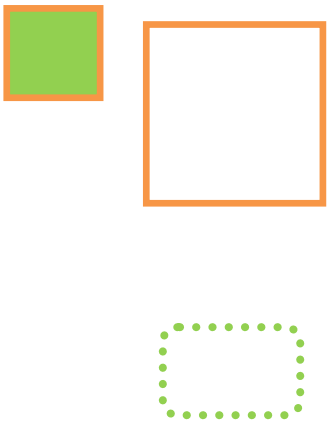

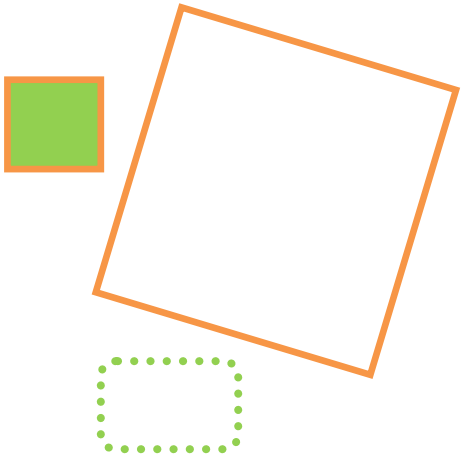

Make a rectangle using these squares and rectangles.

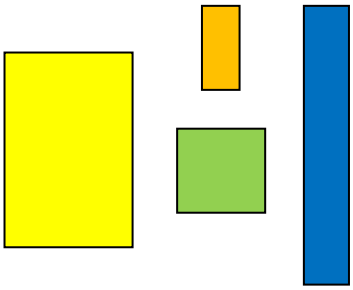

ANSWER

Name: _____

Squares and Rectangles

Draw lines to make

3 squares, 2 rectangles

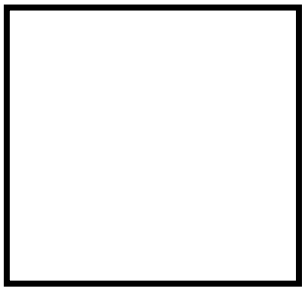

3 large and 4 small squares

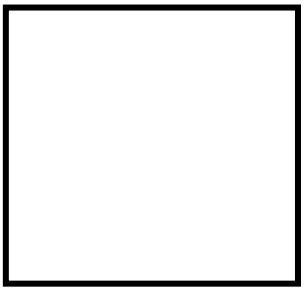

How many green squares and blue rectangle will fit the yellow square?

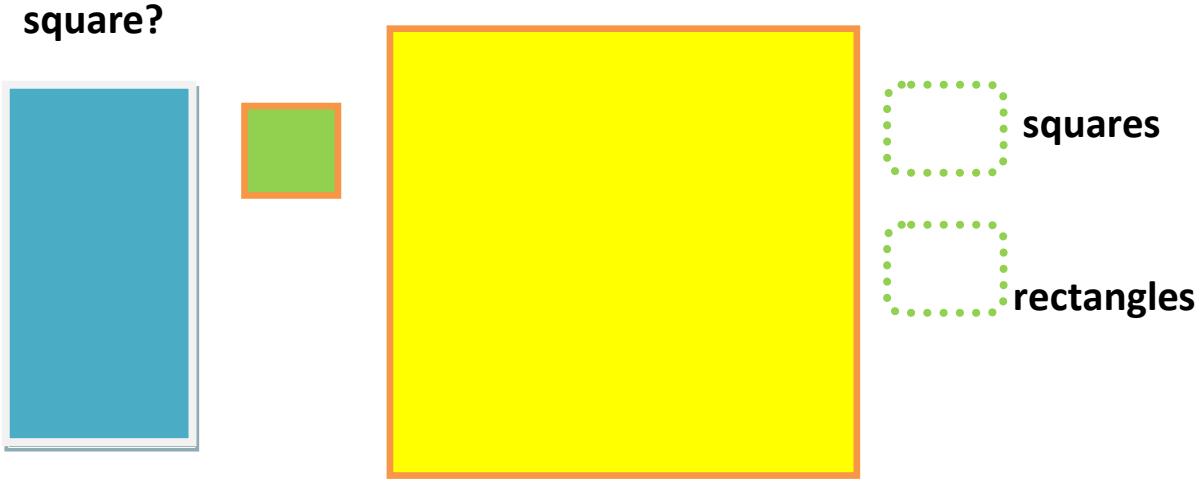

Make a rectangle using these squares and rectangles.

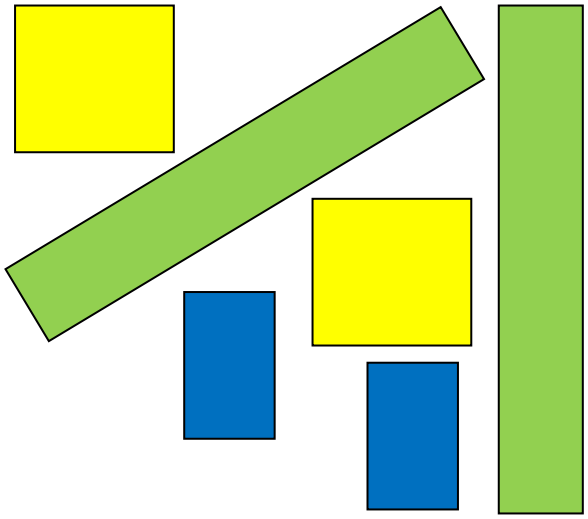

ANSWER

Name: _____

Squares and Rectangles

Draw lines to make

8 small and 2 large squares

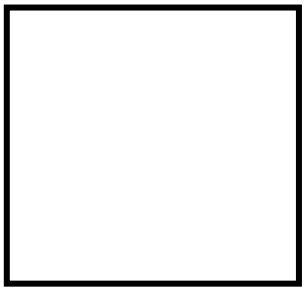

12 small and 1 large square

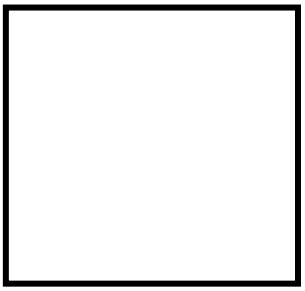

How many green squares and blue rectangle will fit the yellow rectangle?

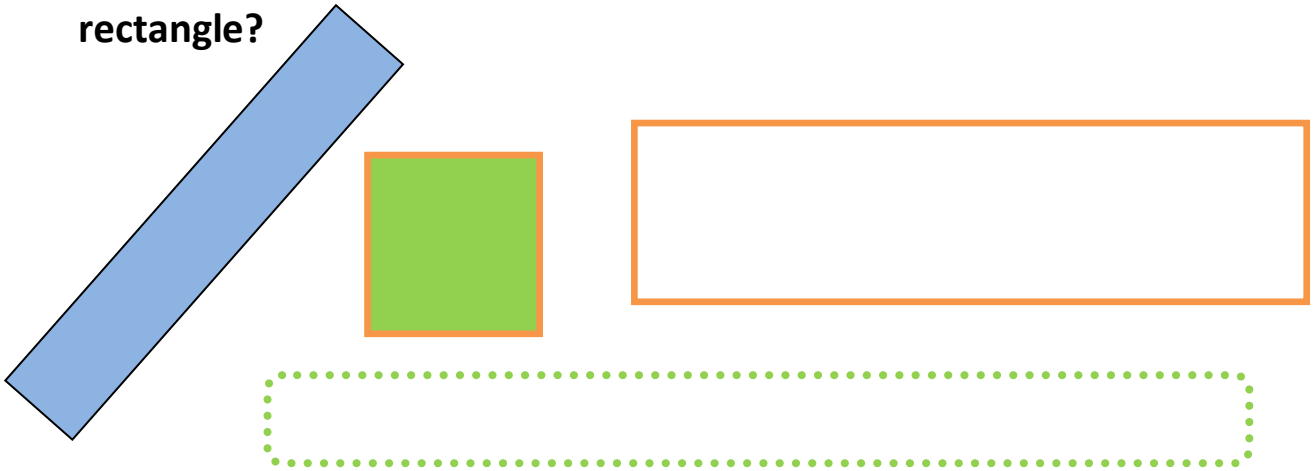

Make a square using these rectangles.

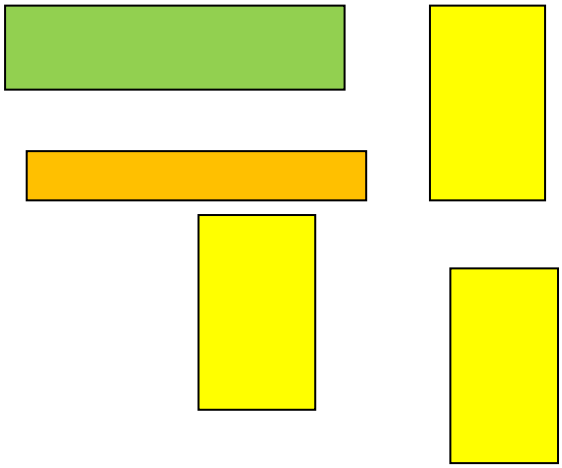

ANSWER

Name: _____

Squares and Rectangles

Draw lines to make

16 squares

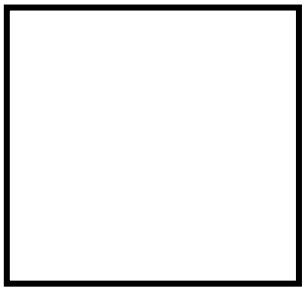

2 rectangles 2 squares

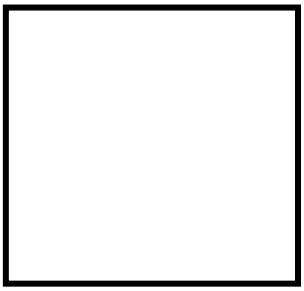

How many green rectangles will fit the orange rectangle?

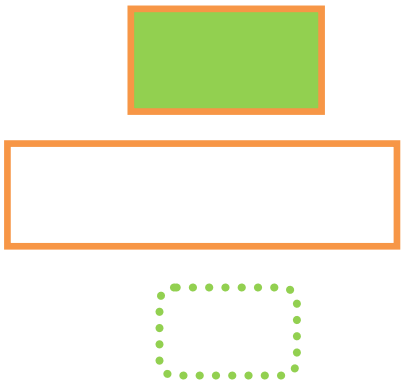

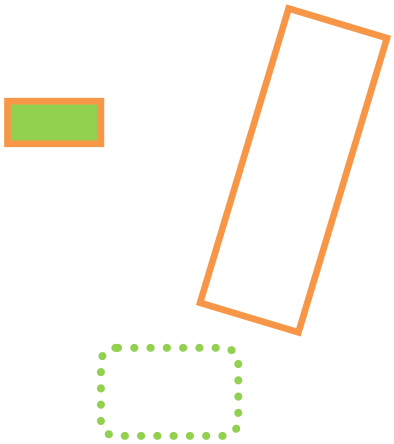

Make a square using these squares and rectangles.

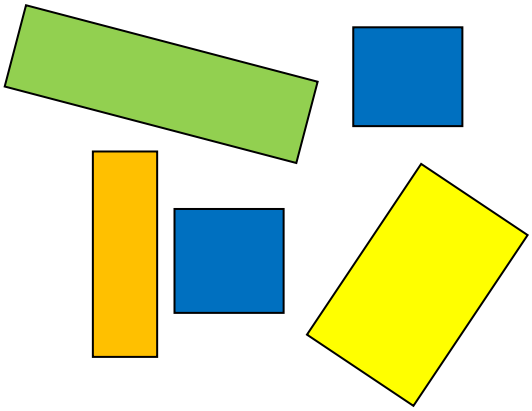

ANSWER

Name: _____

Squares and Rectangles

Draw lines to make

3 rectangles, 4 squares

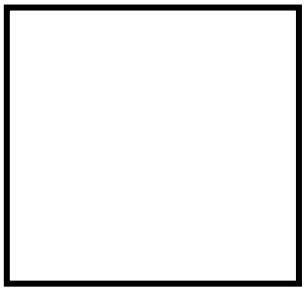

6 rectangles, 4 squares

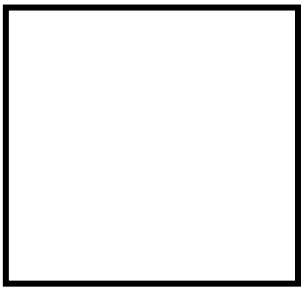

How many yellow squares and green squares together will fit the rectangle?

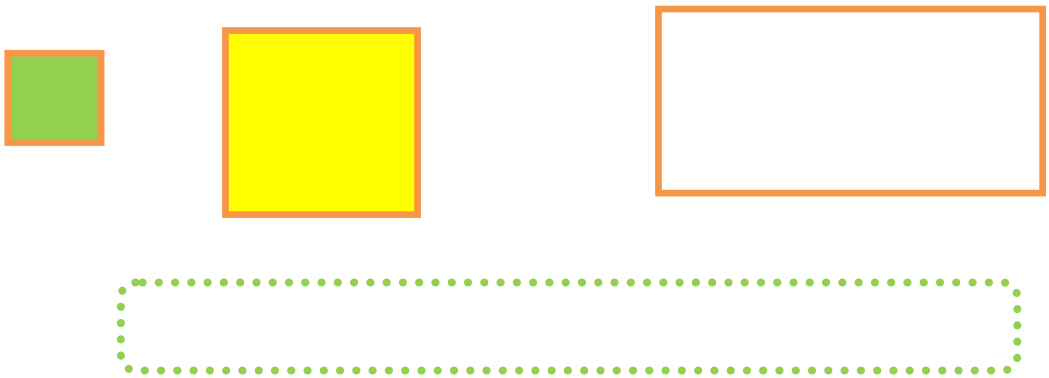

Make a rectangle using these squares and rectangles.

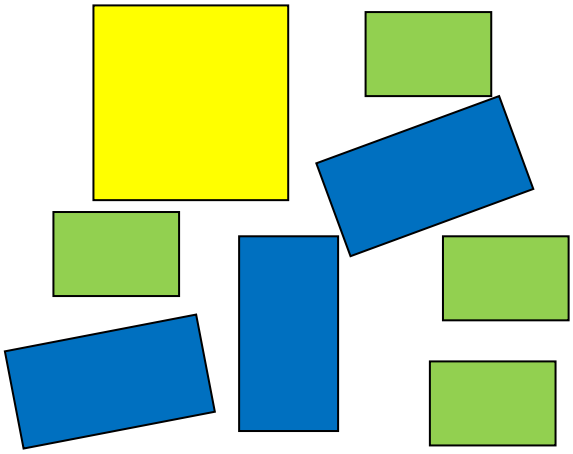

ANSWER

Name: _____

Squares and Rectangles

Draw lines to make

4 rectangles, 8 squares

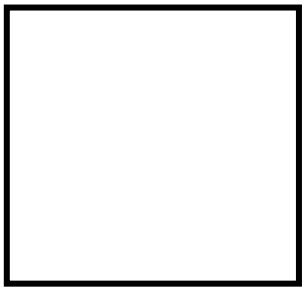

2 rectangles, 8 squares

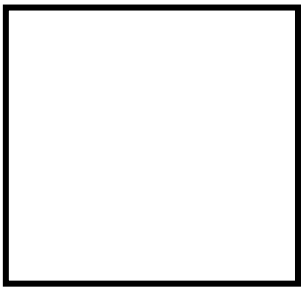

How many yellow squares and green rectangles together will fit the rectangle?

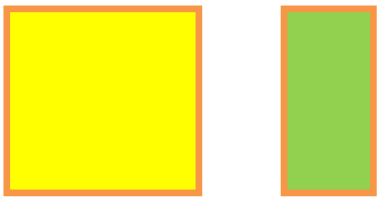

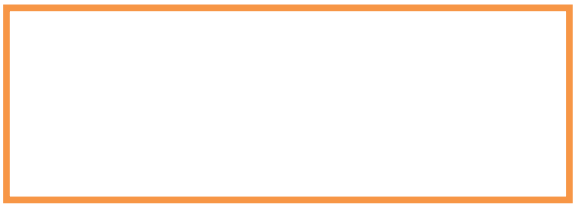

or

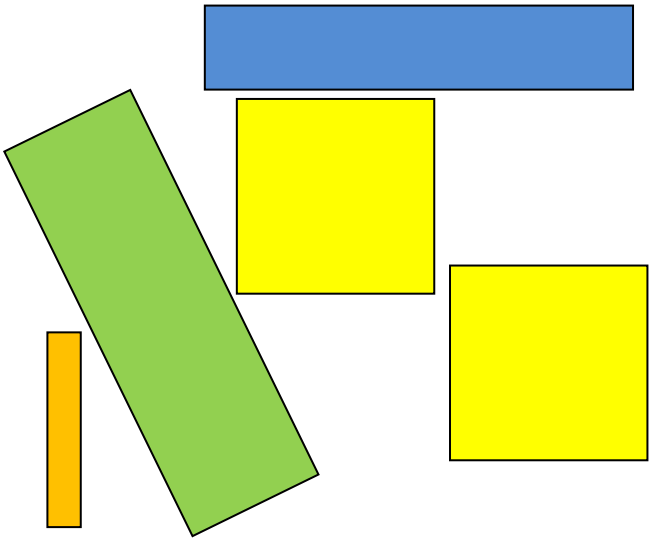

Make a rectangle using these squares and rectangles.

ANSWER

Name: _____

Squares and Rectangles

Draw lines to make

2 rectangles, 12 squares

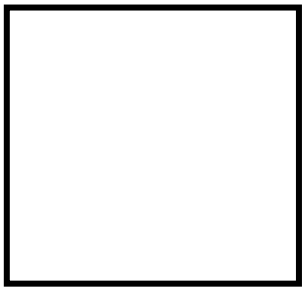

1 rectangles, 12 squares

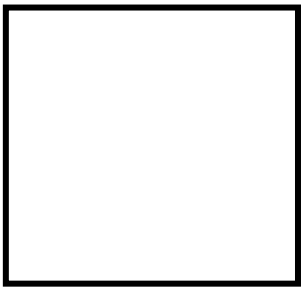

How many yellow rectangles and green rectangles together will fit the square?

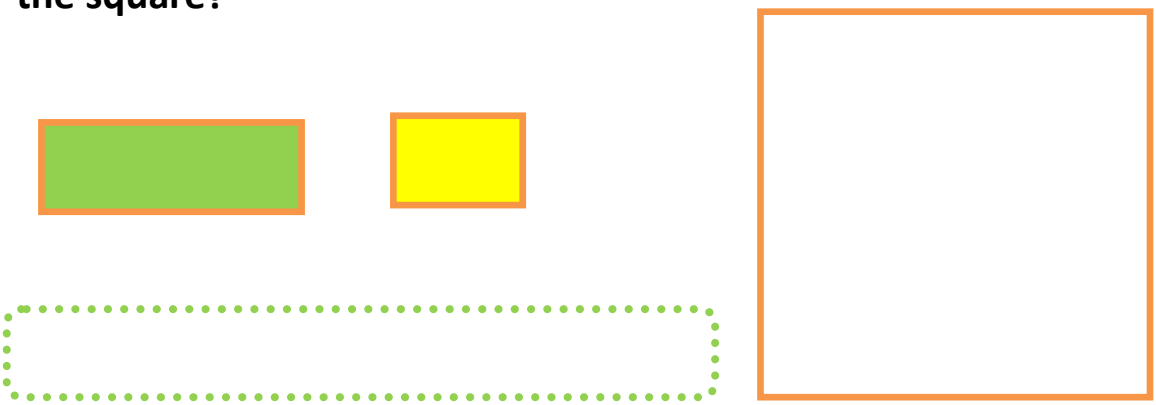

Make a square using these squares.

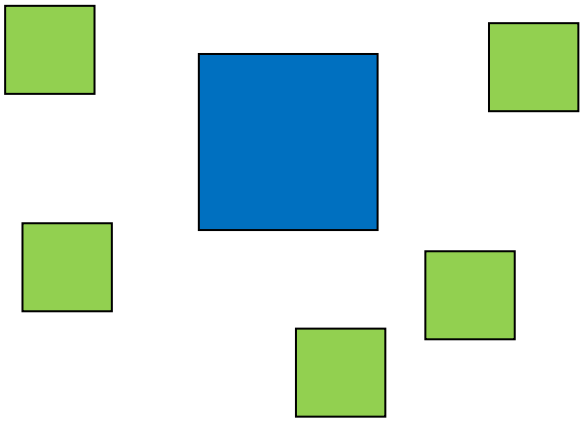

ANSWER

"Visit www.letsshareknowledge.com for more worksheets"