Name:_____

Minutes past the hour

1 Write the time on the clocks as minutes past the hour

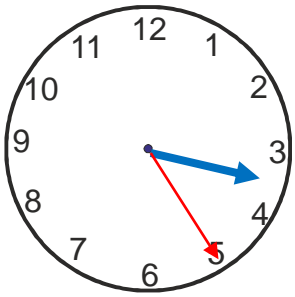

3:20

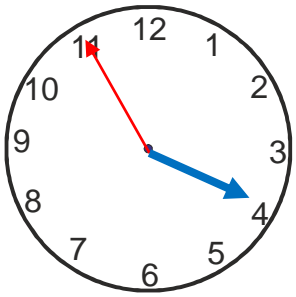

_____

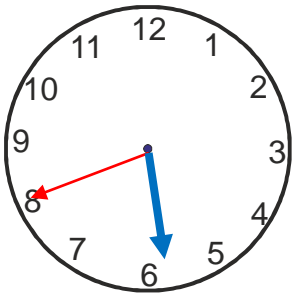

_____

2 Draw the given time on the clock face

6:35

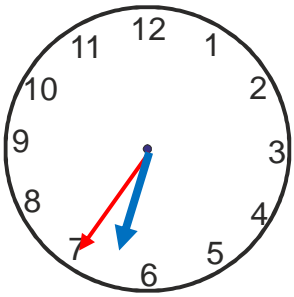

2:10

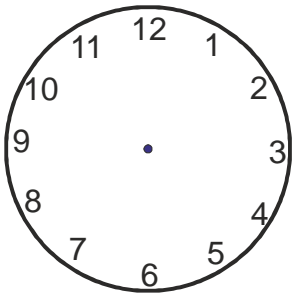

10:10

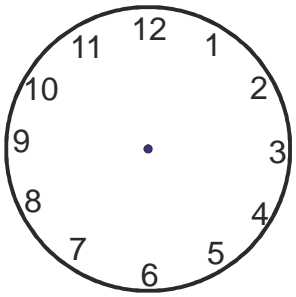

3 Show any time between 10 and 11 on the clock faces. Also write the time.

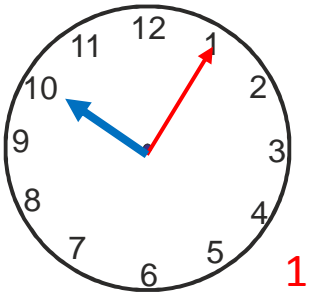

10:05

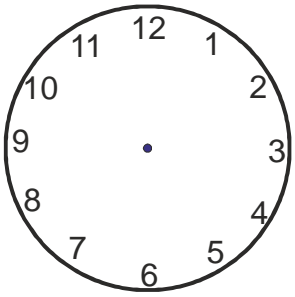

_____

"Please log in to www.letsshareknowledge.com for more worksheets"

Name:_____

Minutes past the hour

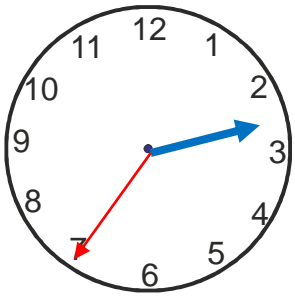

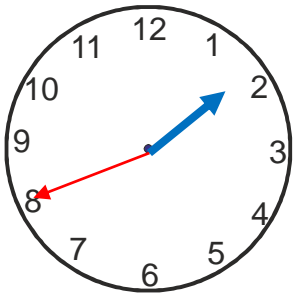

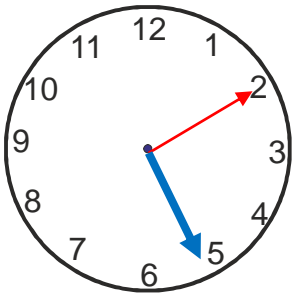

1 Write the time on the clocks as minutes past the hour

_____ _____ _____

2 Draw the given time on the clock face

8:15

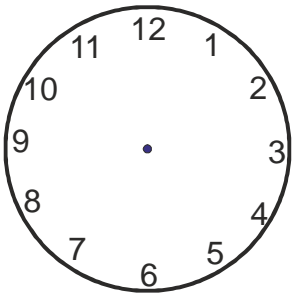

4:25

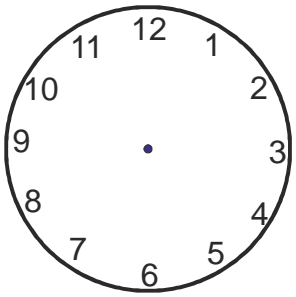

10:40

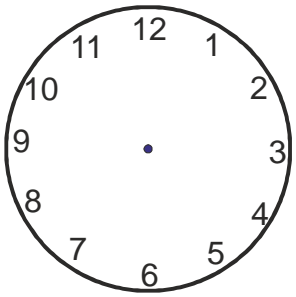

3 Show any time between 12 and 1 on the clock faces. Also write the time.

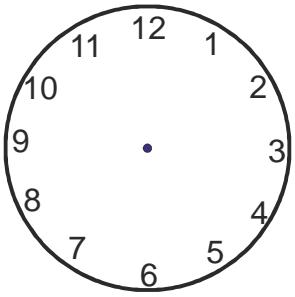

_____

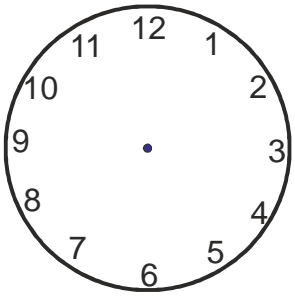

_____

"Please log in to www.letsshareknowledge.com for more worksheets"

Name:_____

Minutes past the hour

1 Write the time on the clocks as minutes past the hour

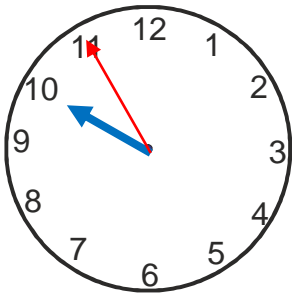

_____

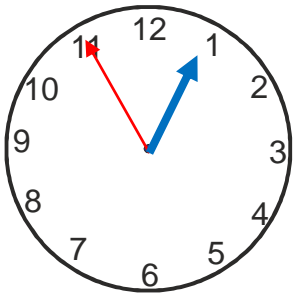

_____

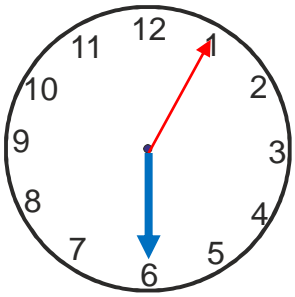

_____

2 Draw the given time on the clock face

1:05

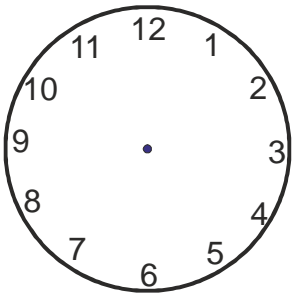

3:45

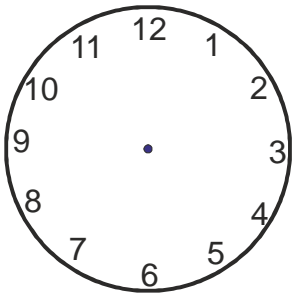

11:20

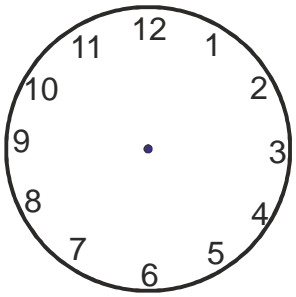

3 Show any time between 5 and 5:30 on the clock faces. Also write the time.

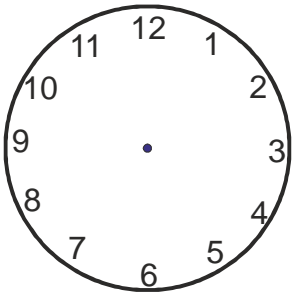

_____

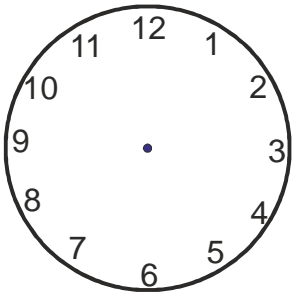

_____

"Please log in to www.letsshareknowledge.com for more worksheets"

Name:_____

Minutes past the hour

1 Write the time on the clocks as minutes past the hour

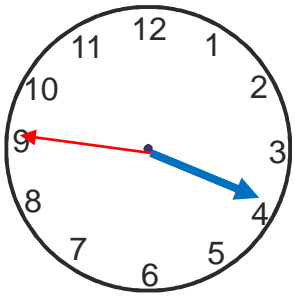

_____

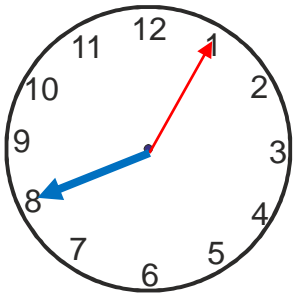

_____

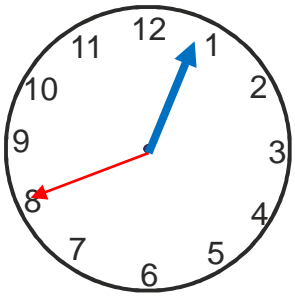

_____

2 Draw the given time on the clock face

12:10

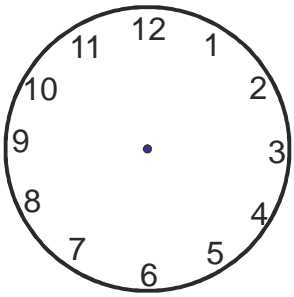

12:45

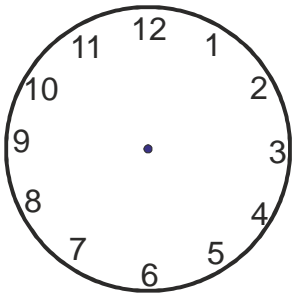

12:55

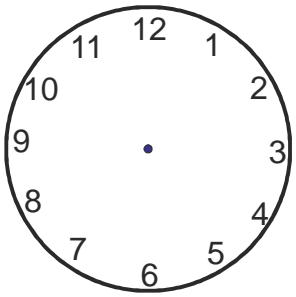

3 Show any time between 2:30 and 3:00 on the clock faces. Also write the time.

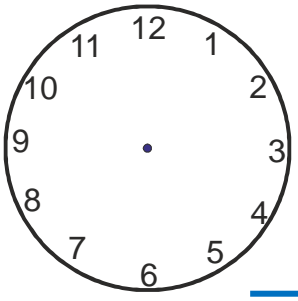

_____

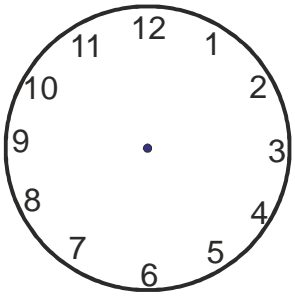

_____

"Please log in to www.letsshareknowledge.com for more worksheets"

Name:_____

Minutes past the hour

1 Write the time on the clocks as minutes past the hour

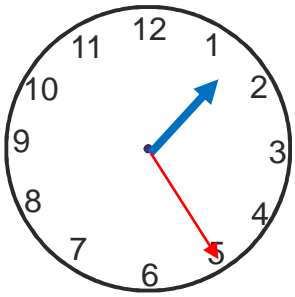

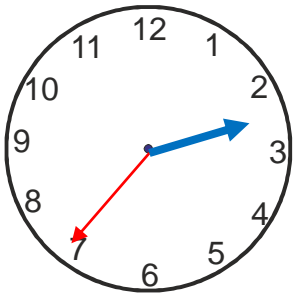

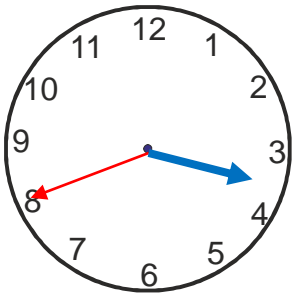

_____ _____ _____

2 Draw the given time on the clock face

5:15

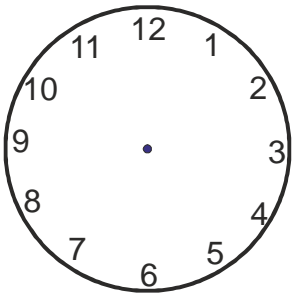

1:50

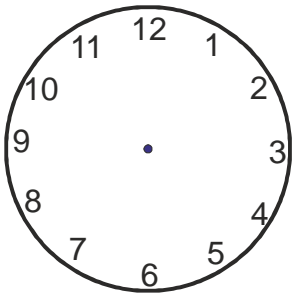

1:30

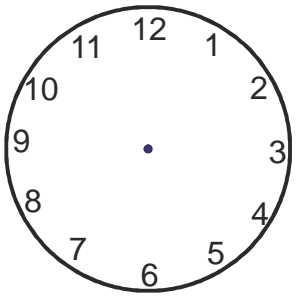

3 Show any time between 10: 10 and 10: 50 on the clock faces. Also write the time.

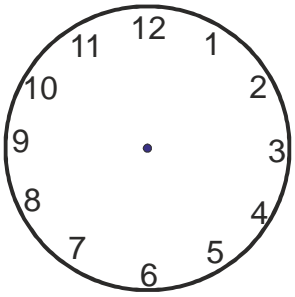

_____

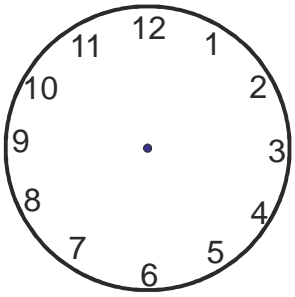

_____

"Please log in to www.letsshareknowledge.com for more worksheets"

Name:_____

Minutes past the hour

1 Write the time on the clocks as minutes past the hour

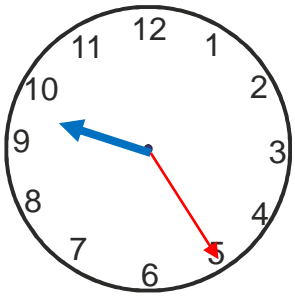

_____

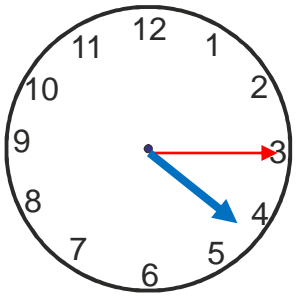

_____

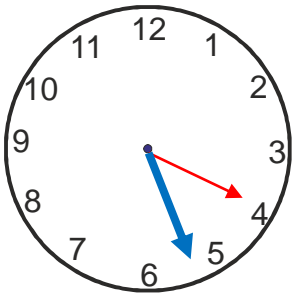

_____

2 Draw the given time on the clock face

7:05

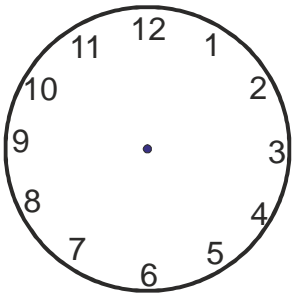

7:20

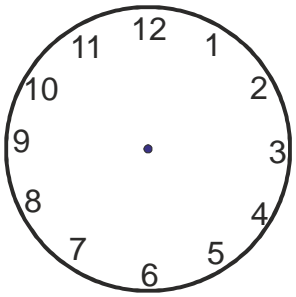

7:45

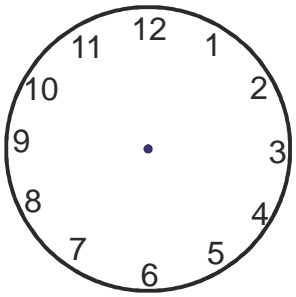

3 Show any time between 2:30 and 2:55 on the clock faces. Also write the time.

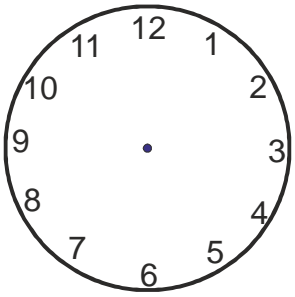

_____

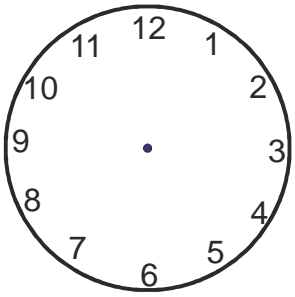

_____

"Please log in to www.letsshareknowledge.com for more worksheets"

Name:_____

Minutes past the hour

1 Write the time on the clocks as minutes past the hour

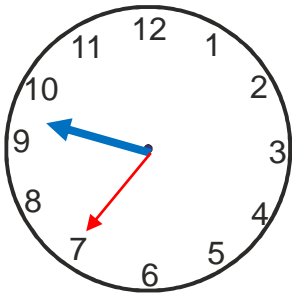

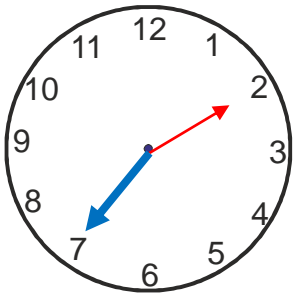

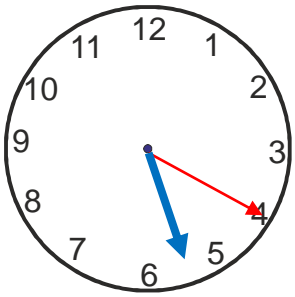

_____ _____ _____

2 Draw the given time on the clock face

5:05

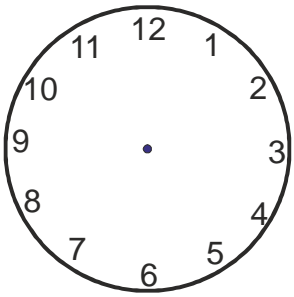

10:55

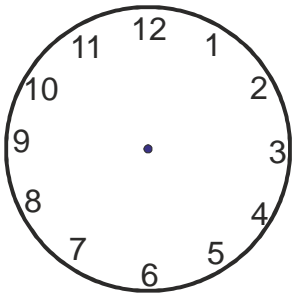

9:10

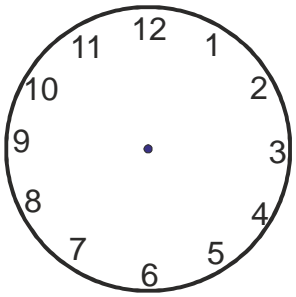

3 Show any time between 3 and 3:30 on the clock faces. Also write the time.

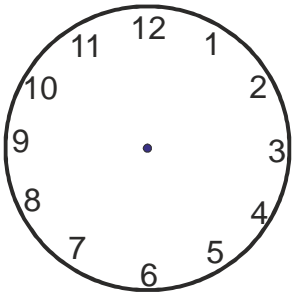

_____

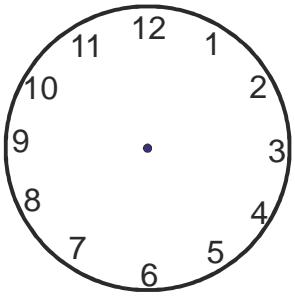

_____

"Please log in to www.letsshareknowledge.com for more worksheets"

Name:_____

Minutes past the hour

1 Write the time on the clocks as minutes past the hour

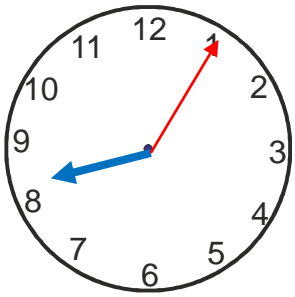

_____

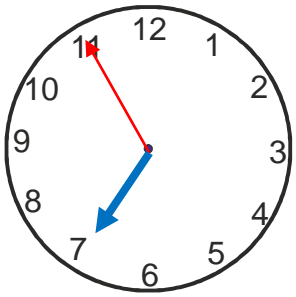

_____

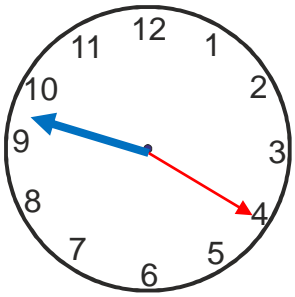

_____

2 Draw the given time on the clock face

10:05

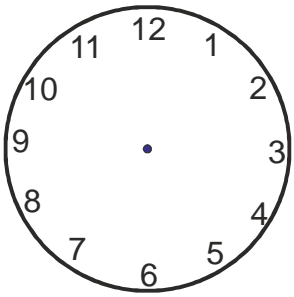

3:40

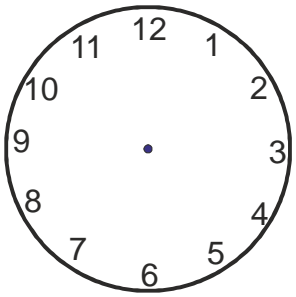

11:25

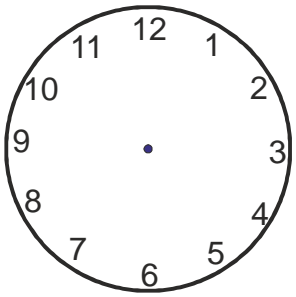

3 Show any time between 6 and 8 on the clock faces. Also write the time.

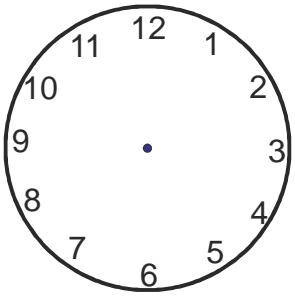

_____

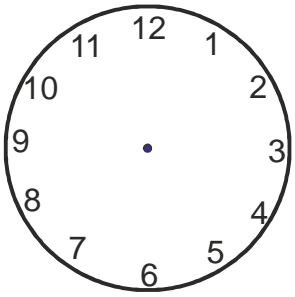

_____

"Please log in to www.letsshareknowledge.com for more worksheets"

Name:_____

Minutes past the hour

1 Write the time on the clocks as minutes past the hour

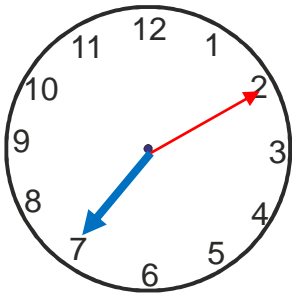

_____

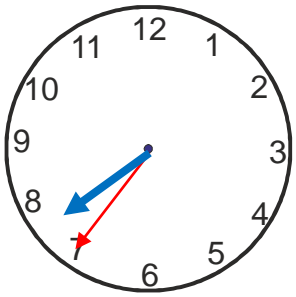

_____

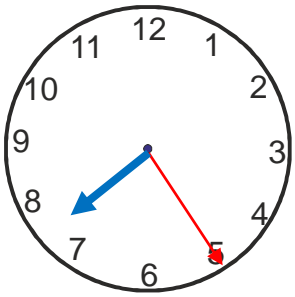

_____

2 Draw the given time on the clock face

9:35

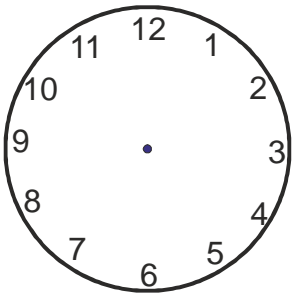

12:40

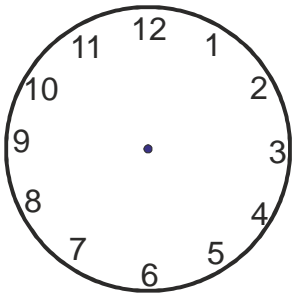

11:20

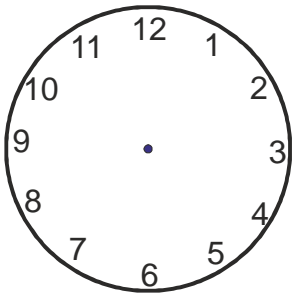

3 Show any time between 5 and 8 on the clock faces. Also write the time.

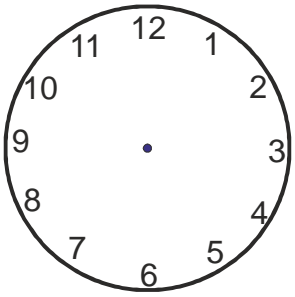

_____

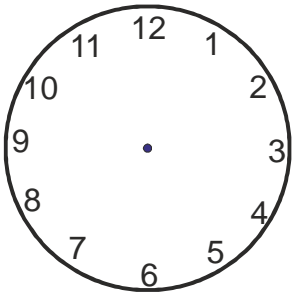

_____

"Please log in to www.letsshareknowledge.com for more worksheets"

Name:_____

Minutes past the hour

1 Write the time on the clocks as minutes past the hour

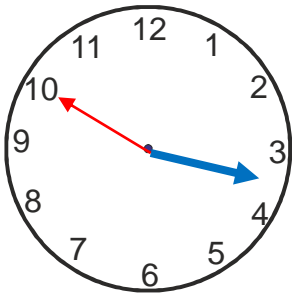

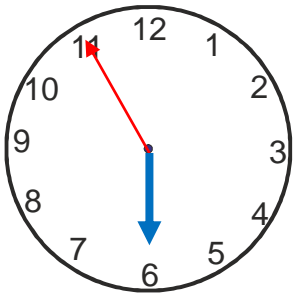

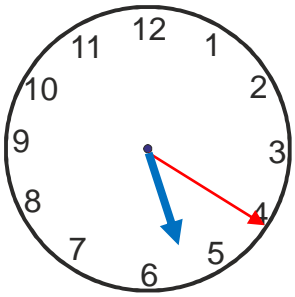

_____ _____ _____

2 Draw the given time on the clock face

12:15

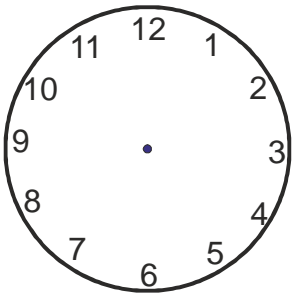

2:20

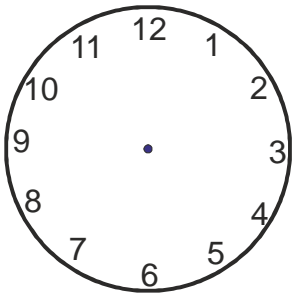

12:30

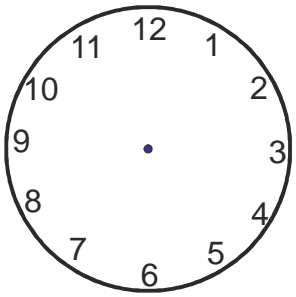

3 Show any time between 11 and 12 on the clock faces. Also write the time.

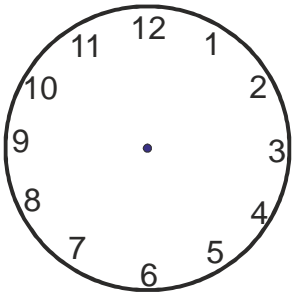

_____

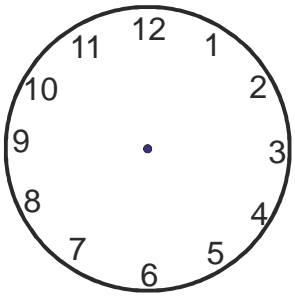

_____

"Please log in to www.letsshareknowledge.com for more worksheets"